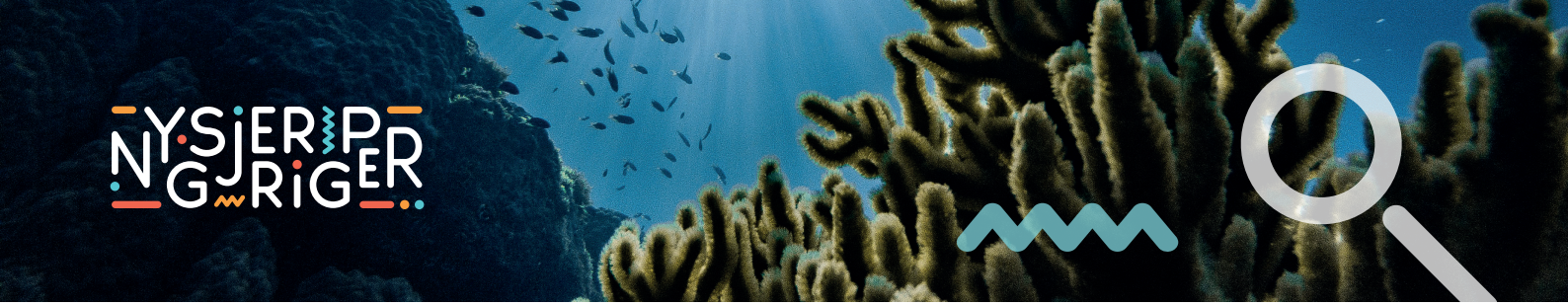

Sudoku

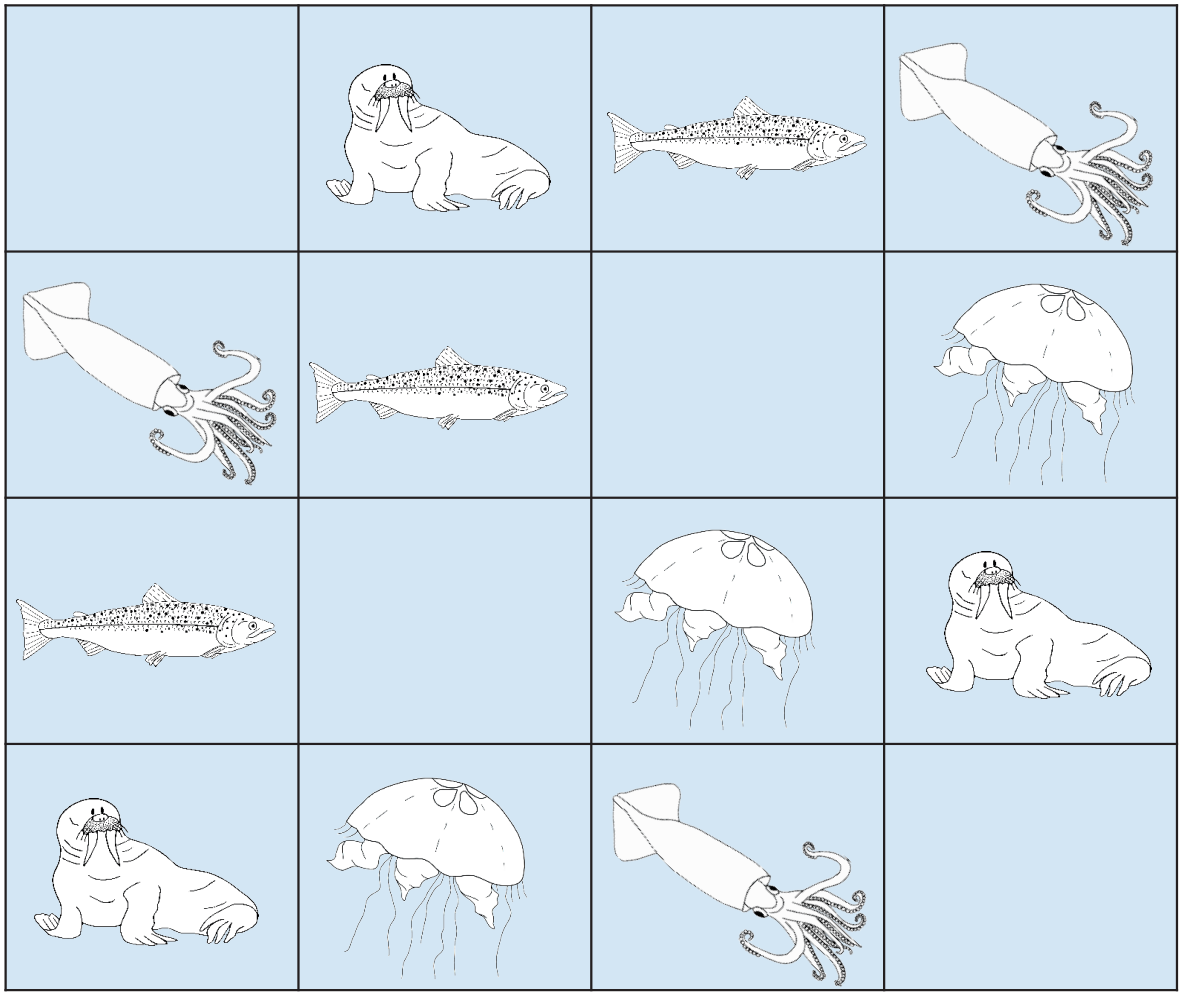

Illustrasjoner Gro Wollebæk

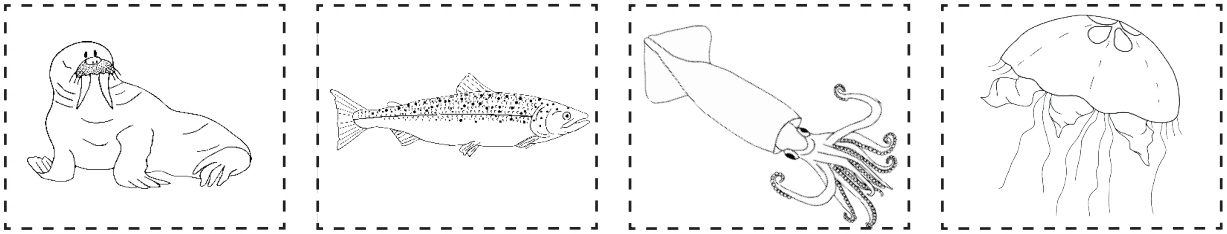

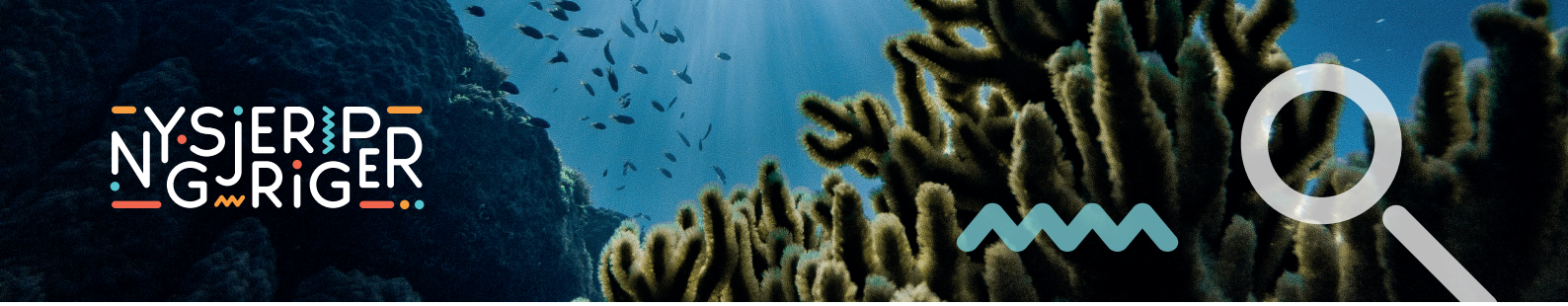

Klipp ut disse 4 brikkene og sett dem på riktig plass i rutenettet over. Husk at du ikke skal ha samme figur i samme rad vannrett eller loddrett. Lykke til!

Sudoku

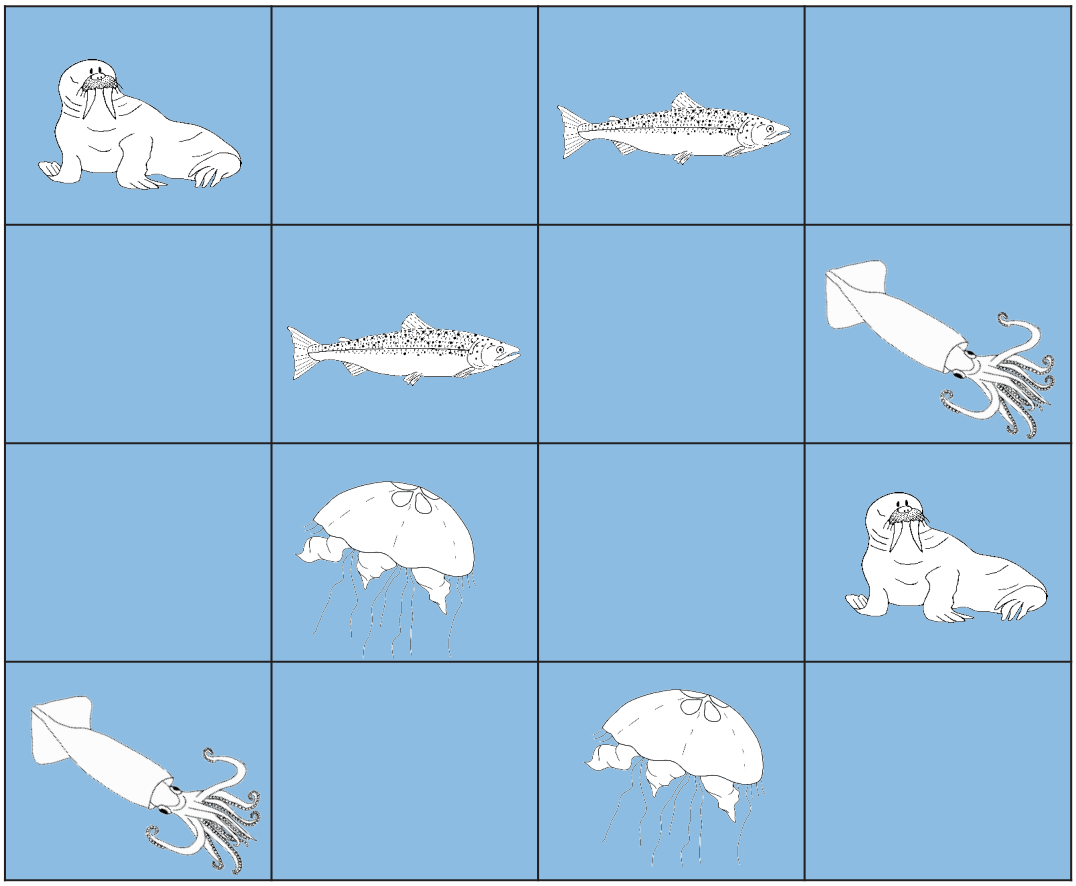

Illustrasjoner Gro Wollebæk

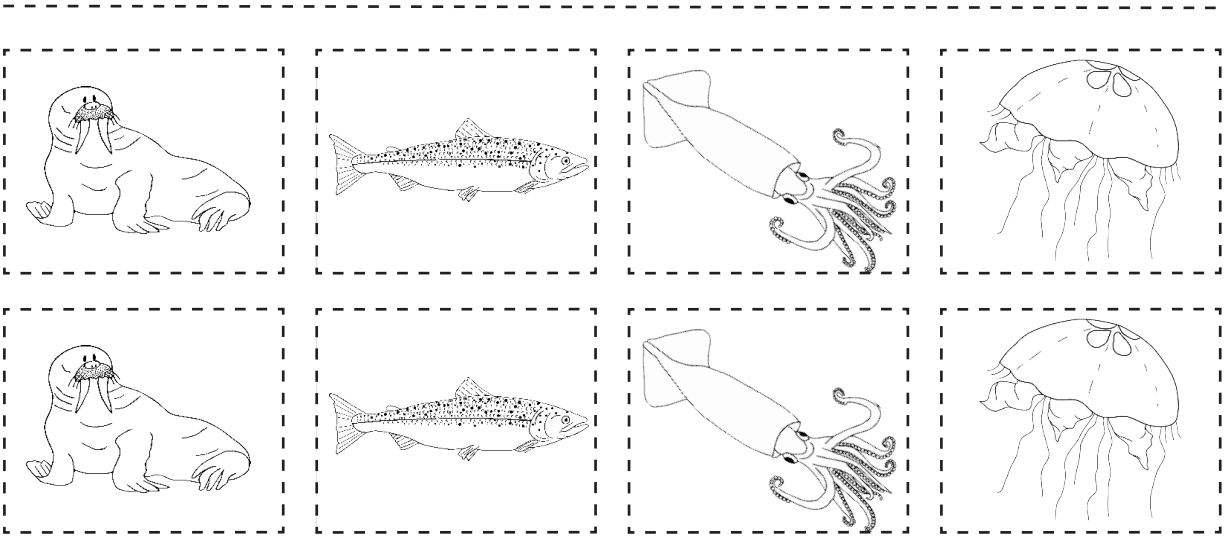

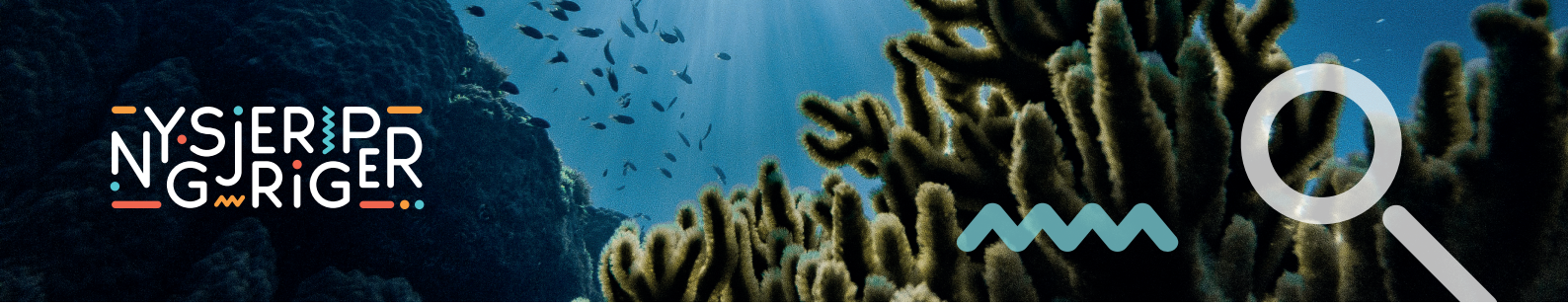

Klipp ut disse 8 brikkene og sett dem på riktig plass i rutenettet over. Husk at du ikke skal ha samme figur i samme rad vannrett eller loddrett. Lykke til!

Sudoku

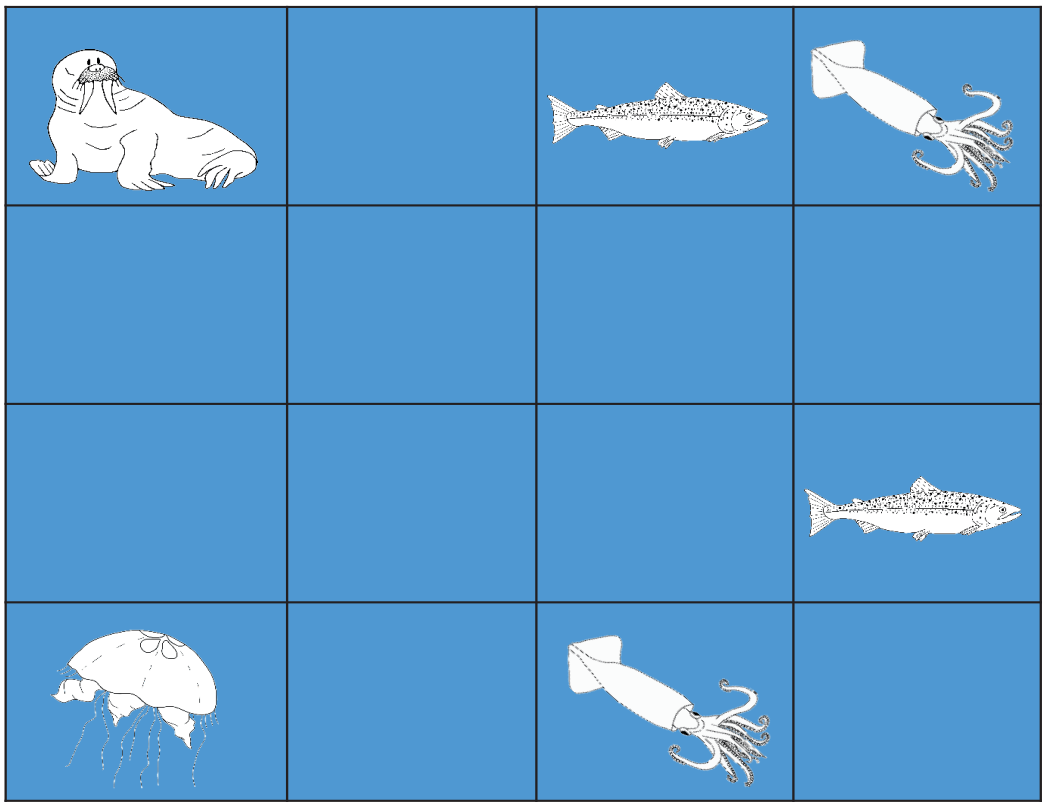

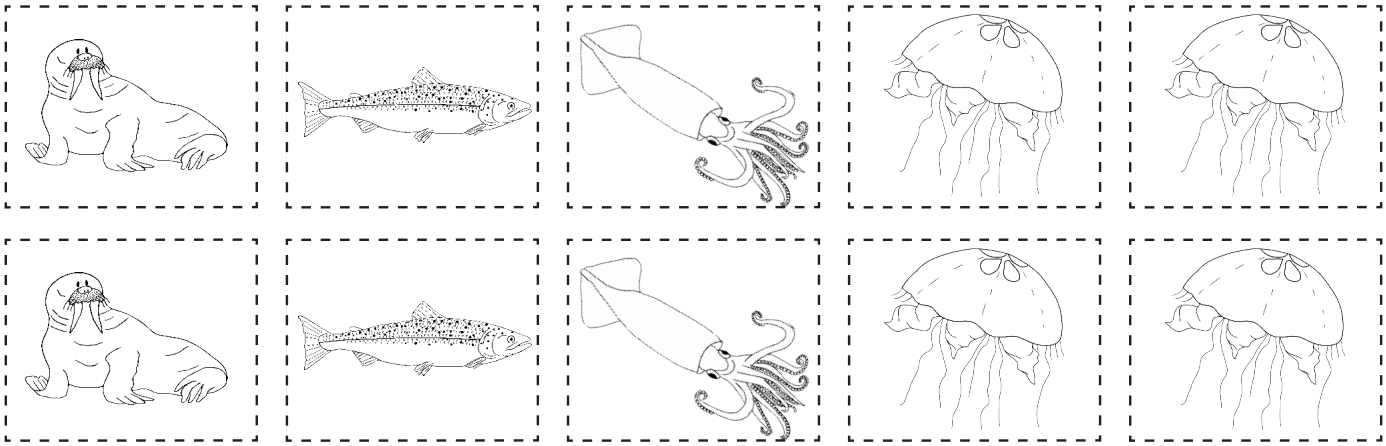

Klipp ut disse 10 brikkene og sett dem på riktig plass i rutenettet over. Husk at du ikke skal ha samme figur i samme rad vannrett eller loddrett. Lykke til!

Forskningsrådet

Jeg kan telle

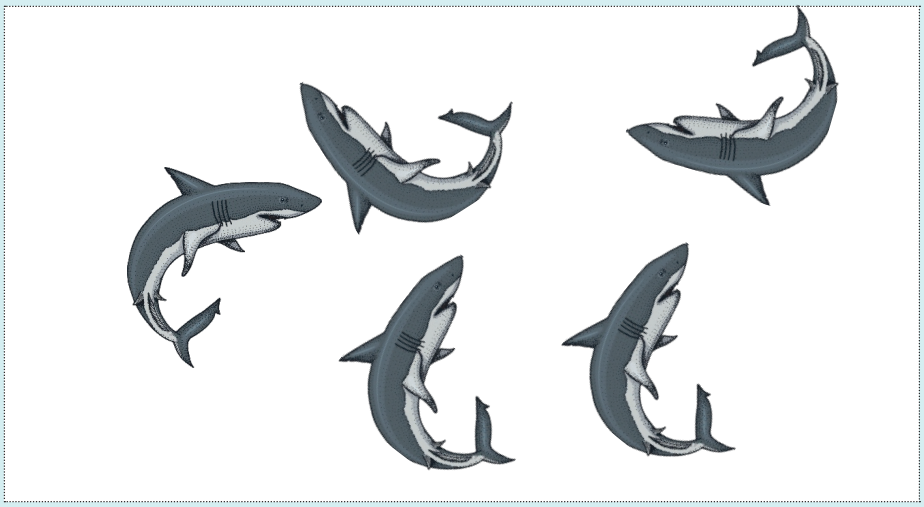

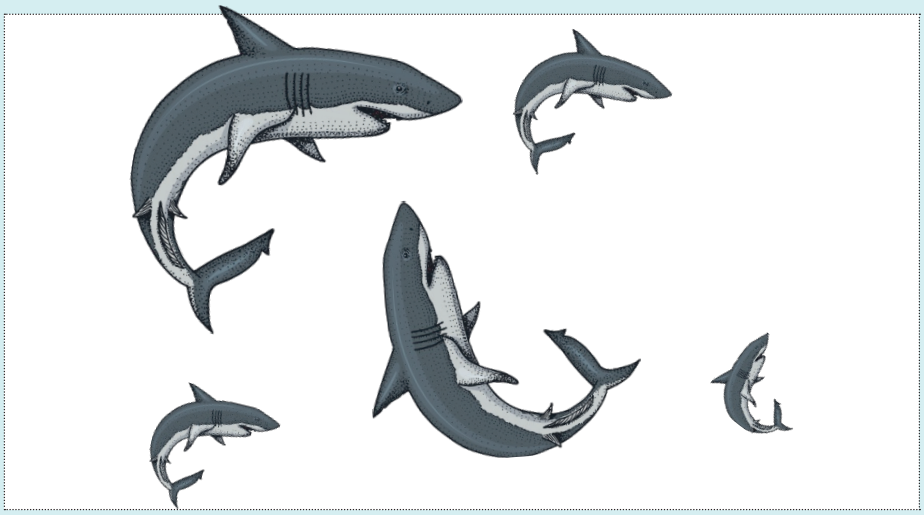

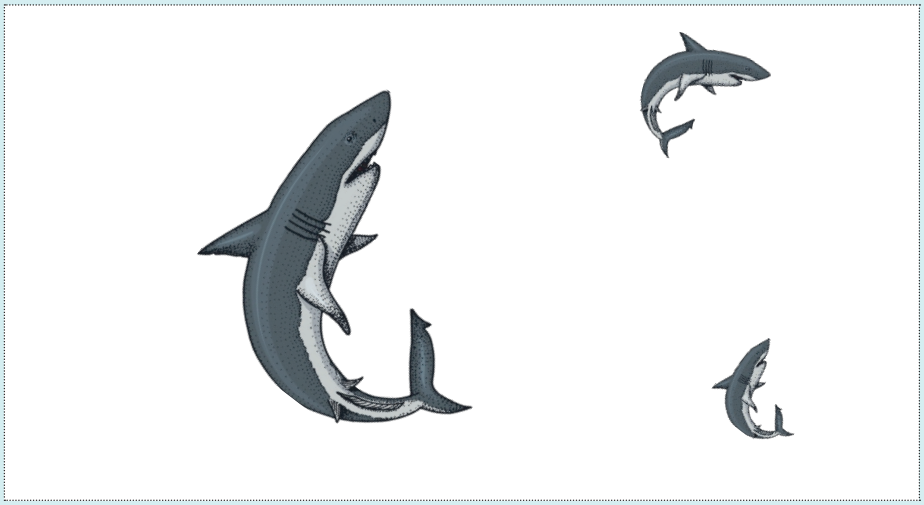

Illustrasjon shutterstock

Forskningsrådet

Jeg kan telle

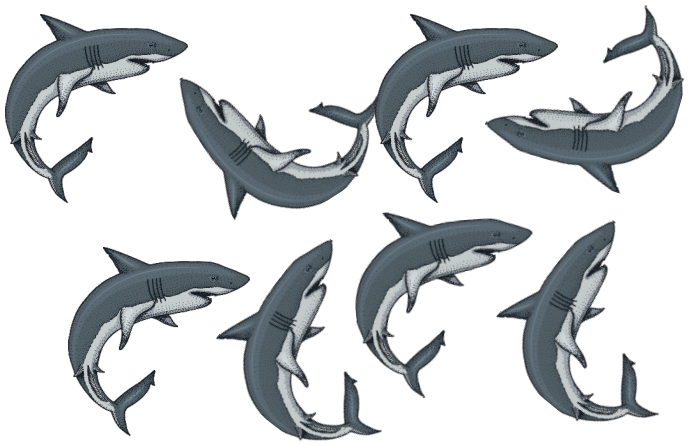

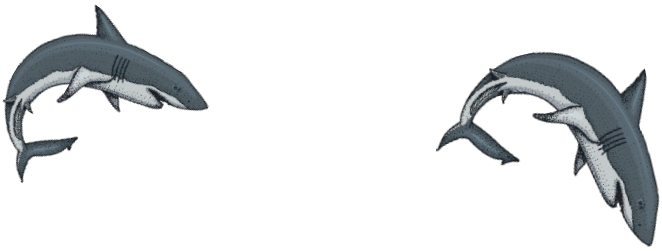

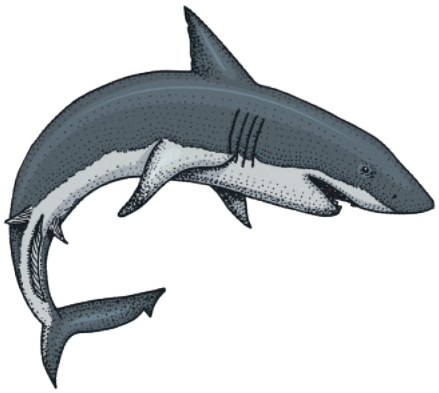

Illustrasjon shutterstock

Forskningsrådet

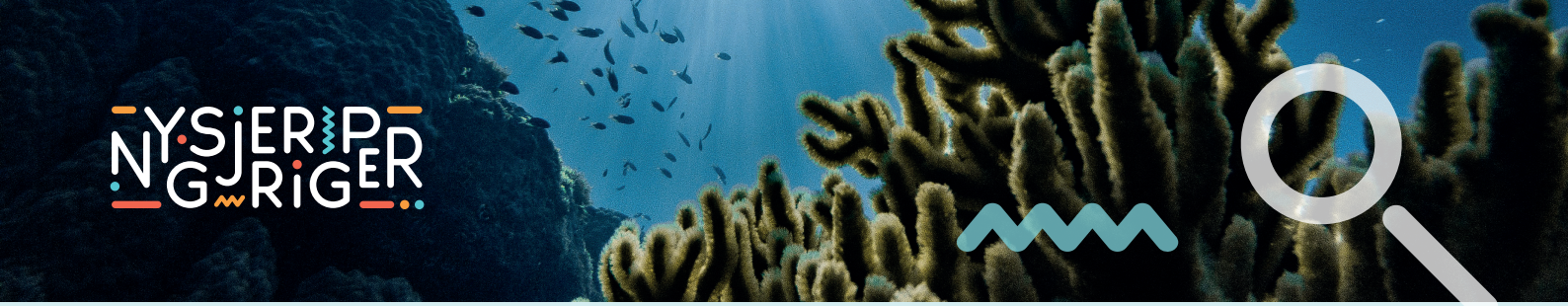

Jeg kan telle

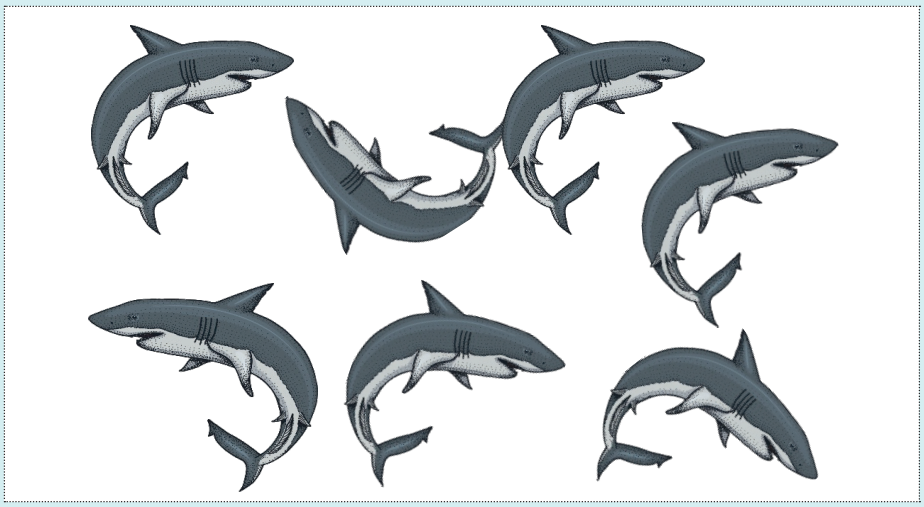

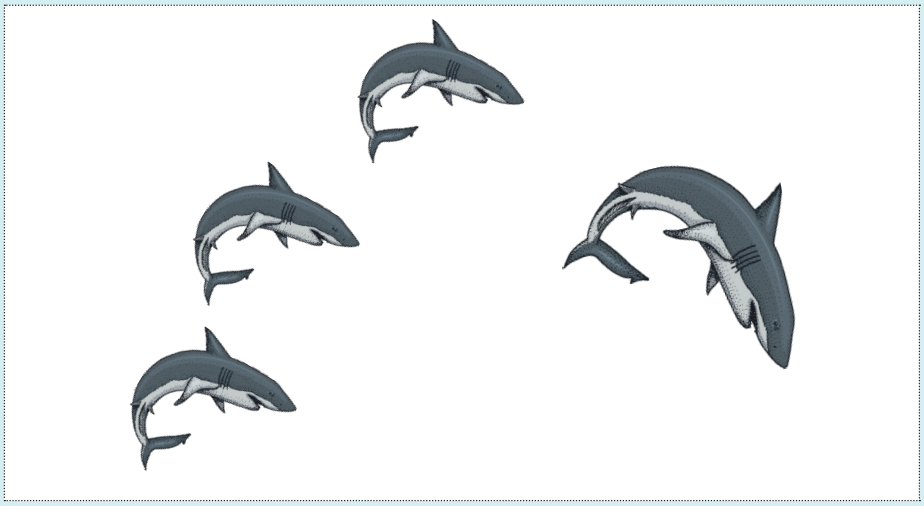

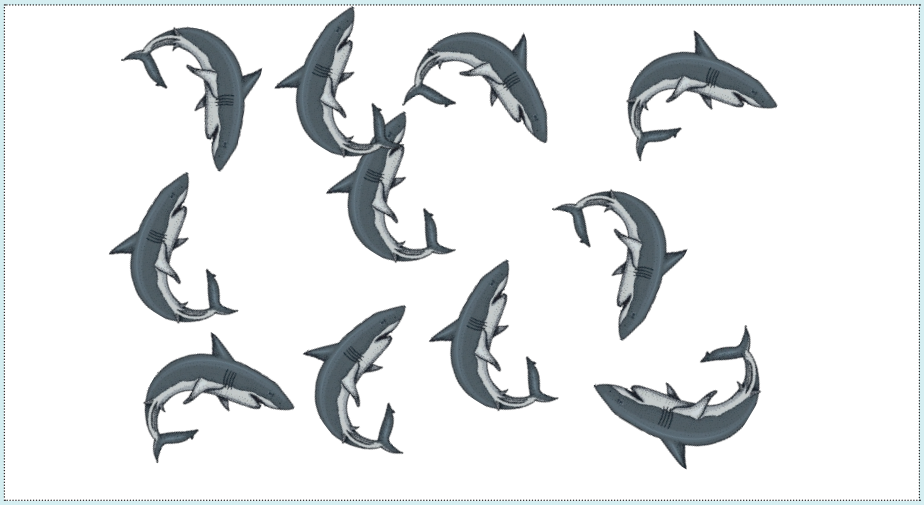

Illustrasjon shutterstock

Forskningsrådet

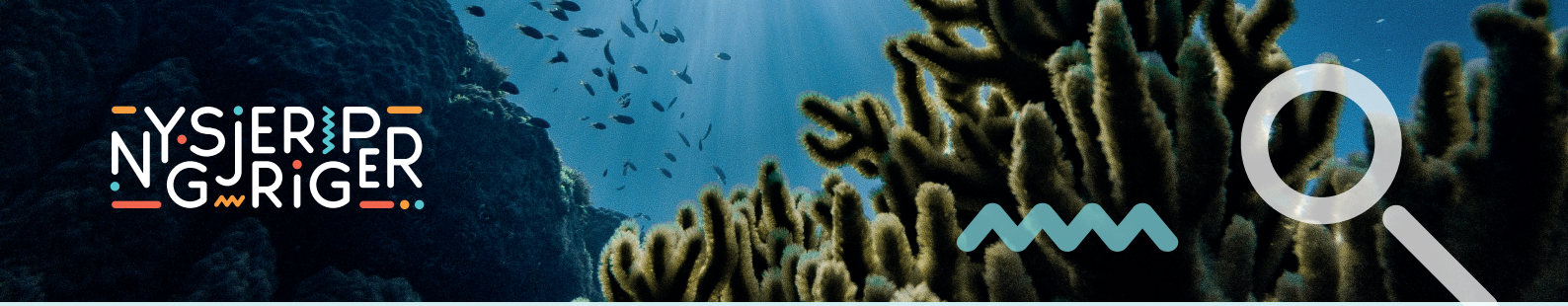

Jeg kan telle

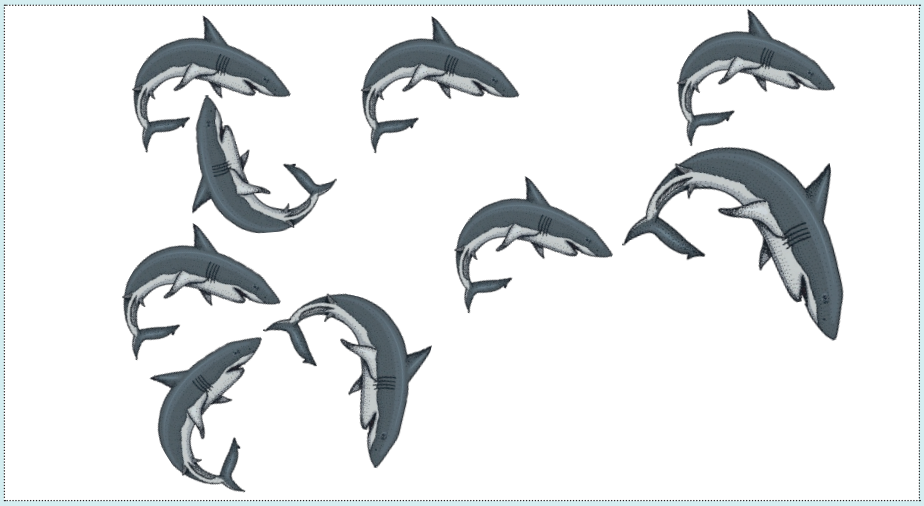

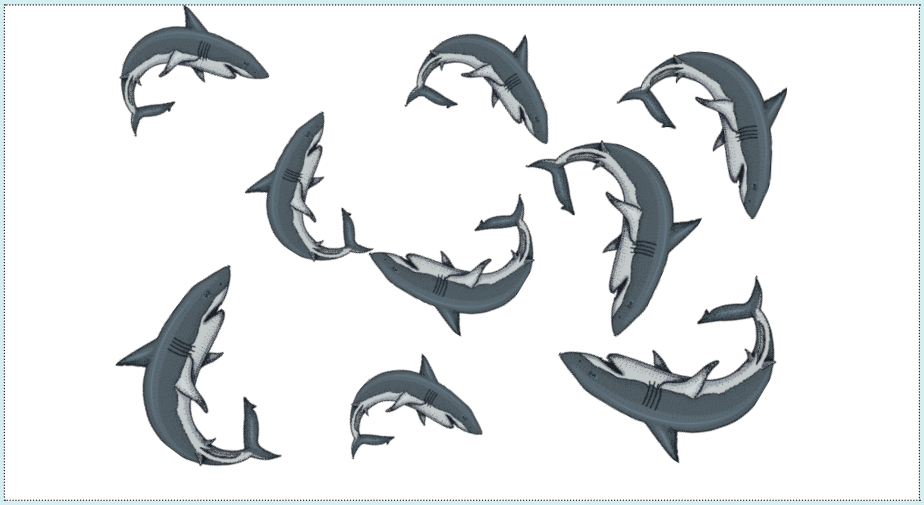

Illustrasjon shutterstock

Jeg kan telle

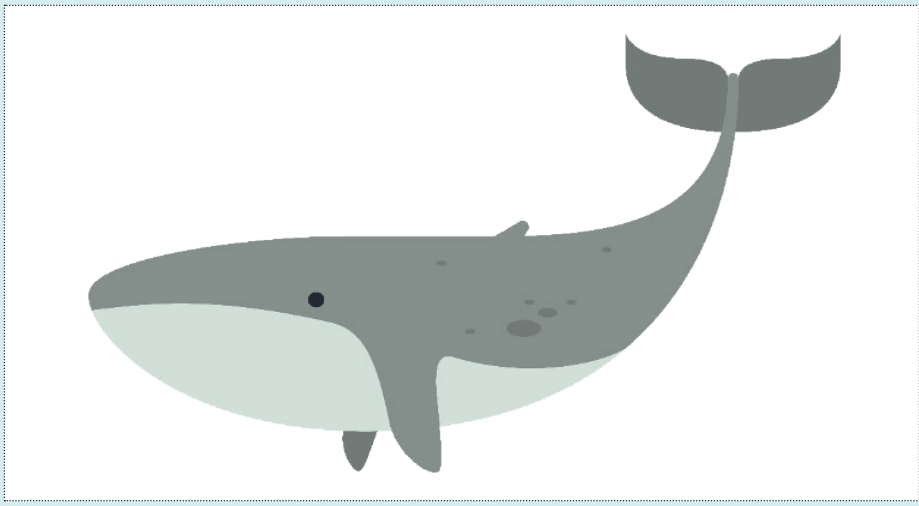

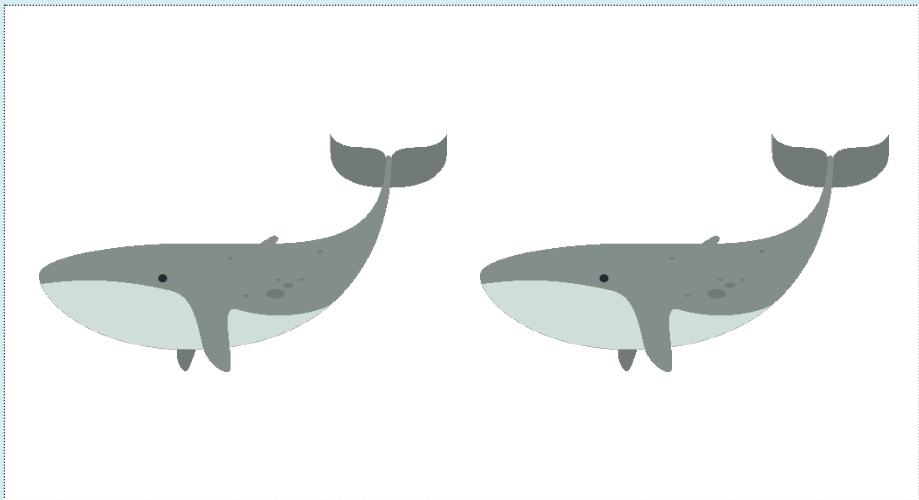

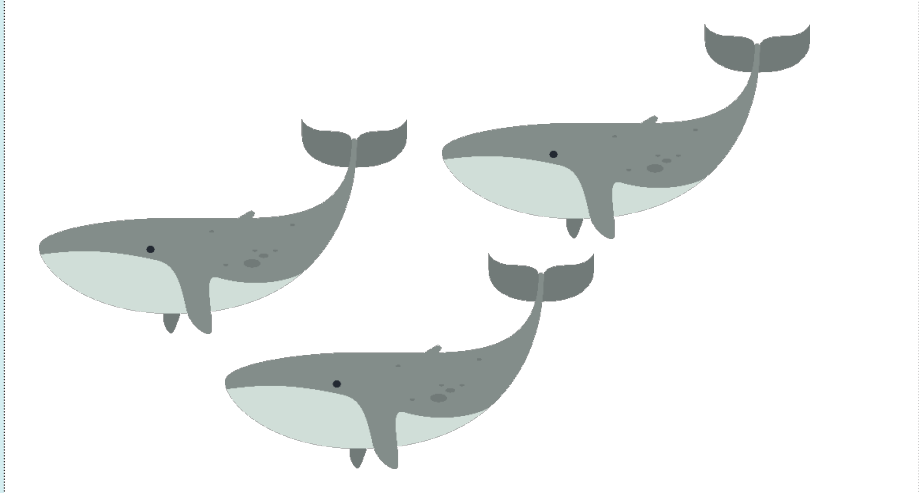

Illustrasjon shutterstock

Forskningsrådet

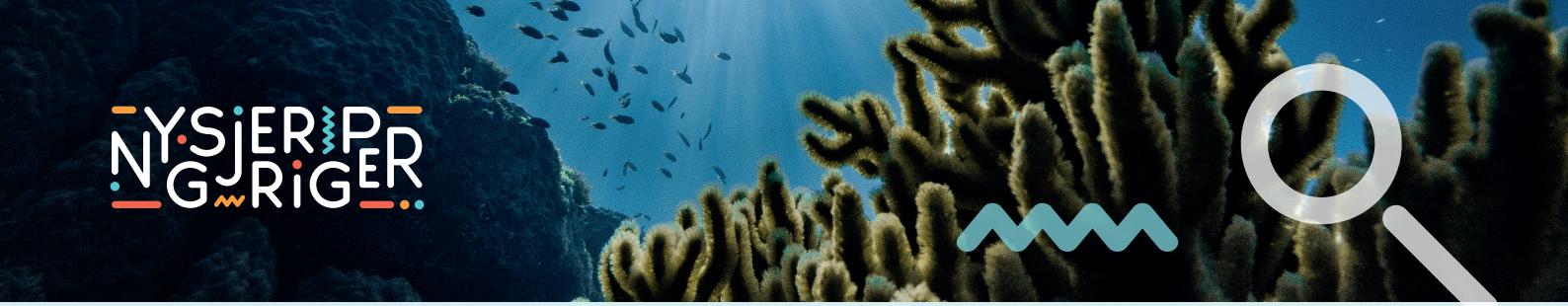

Jeg kan telle

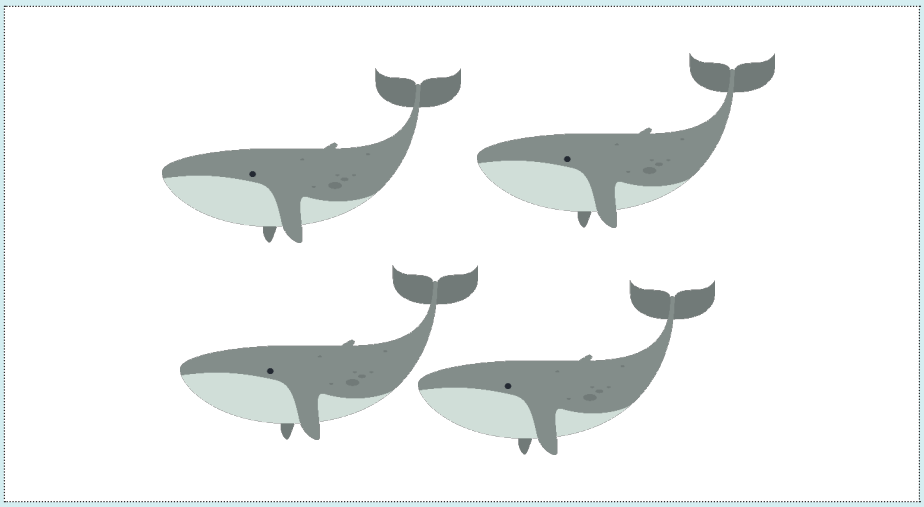

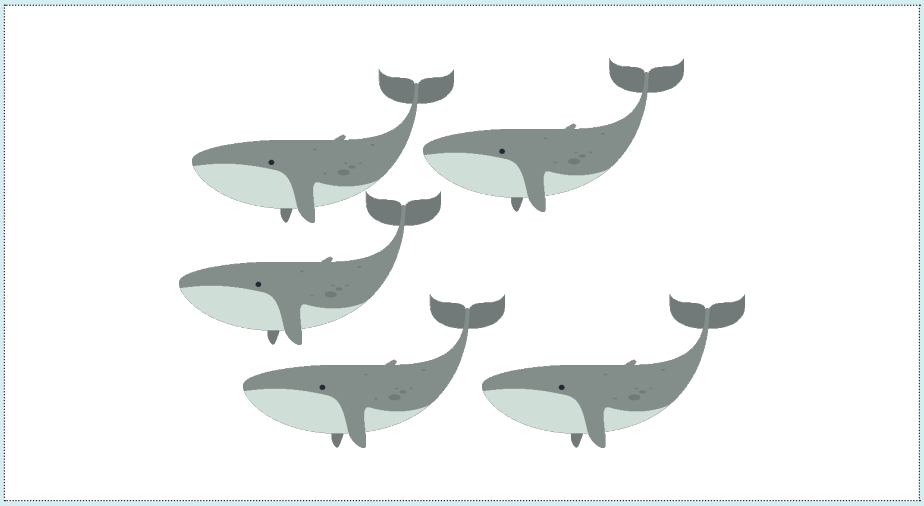

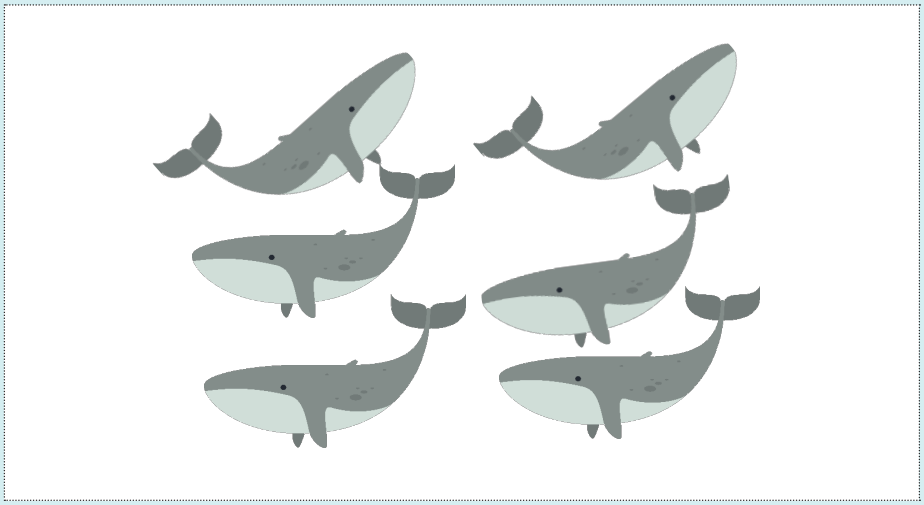

Illustrasjon shutterstock

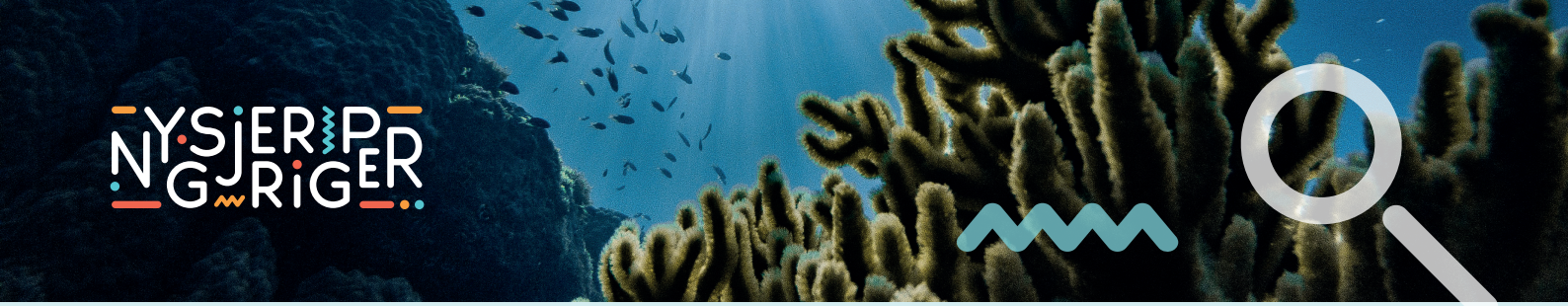

Jeg kan telle

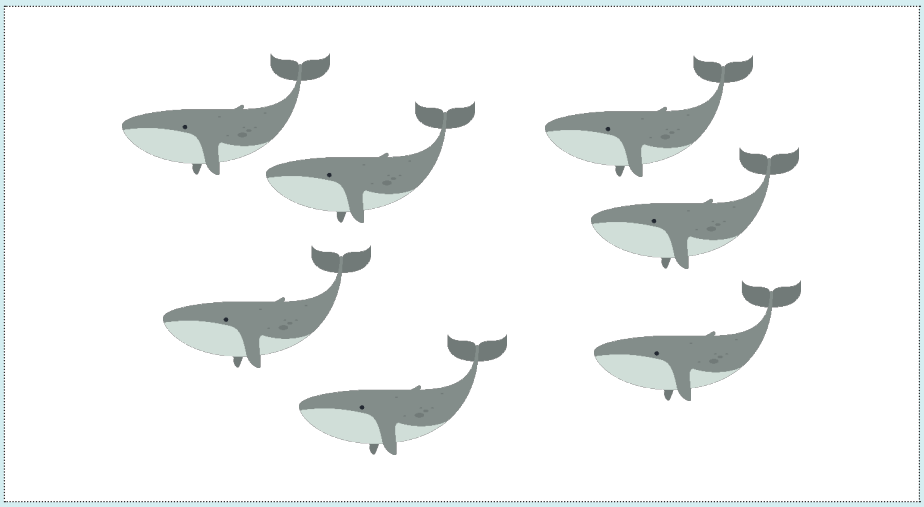

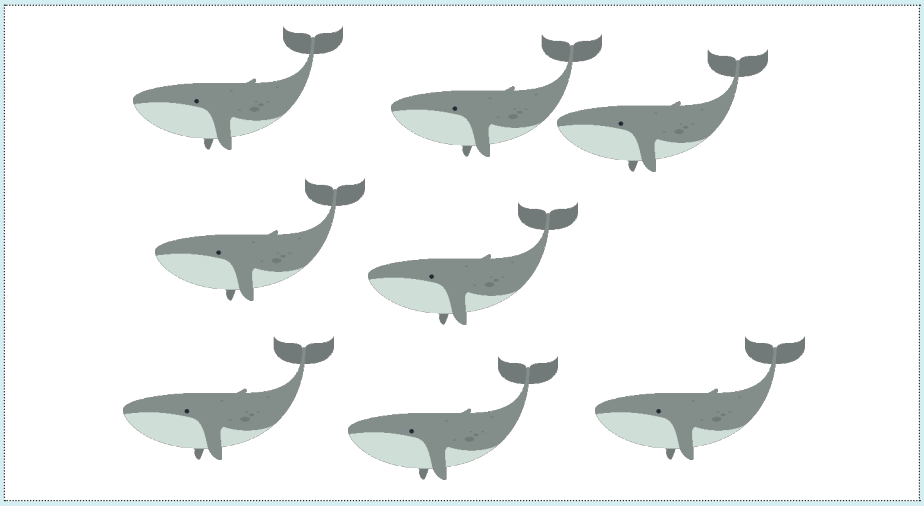

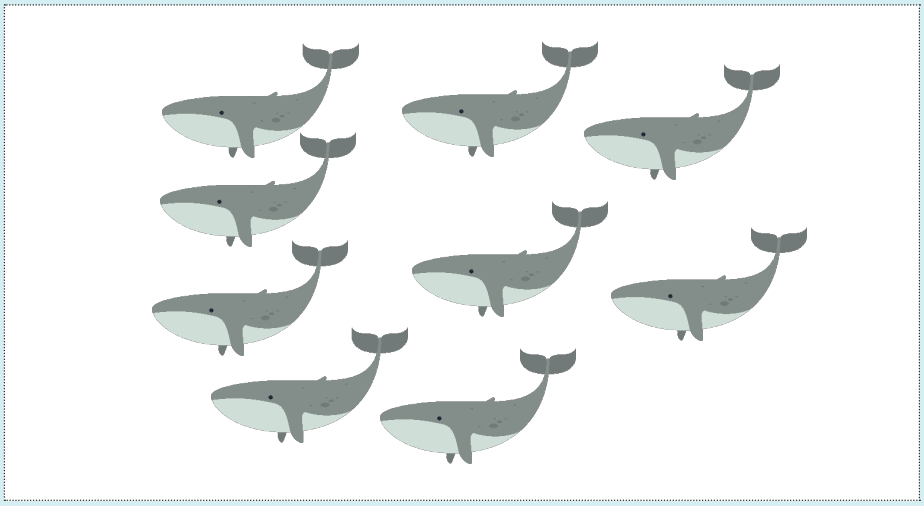

Illustrasjon shutterstock

Forskningsrådet

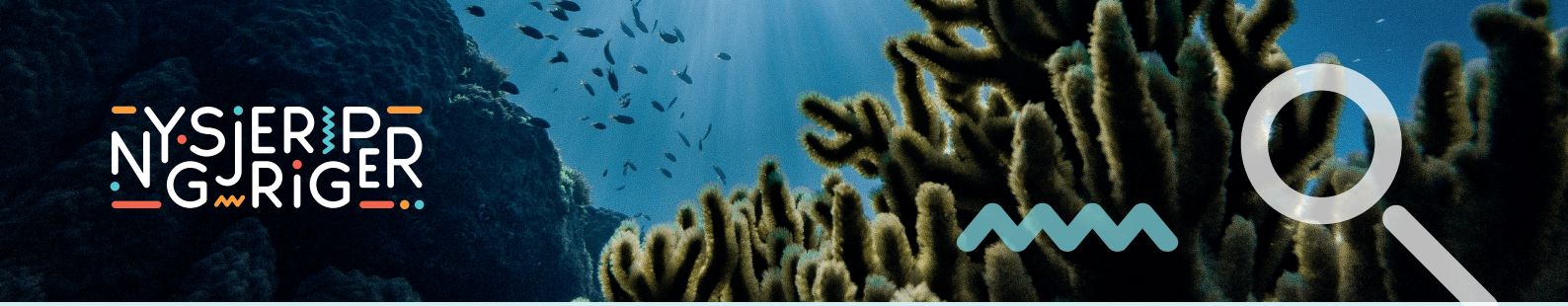

Jeg kan telle

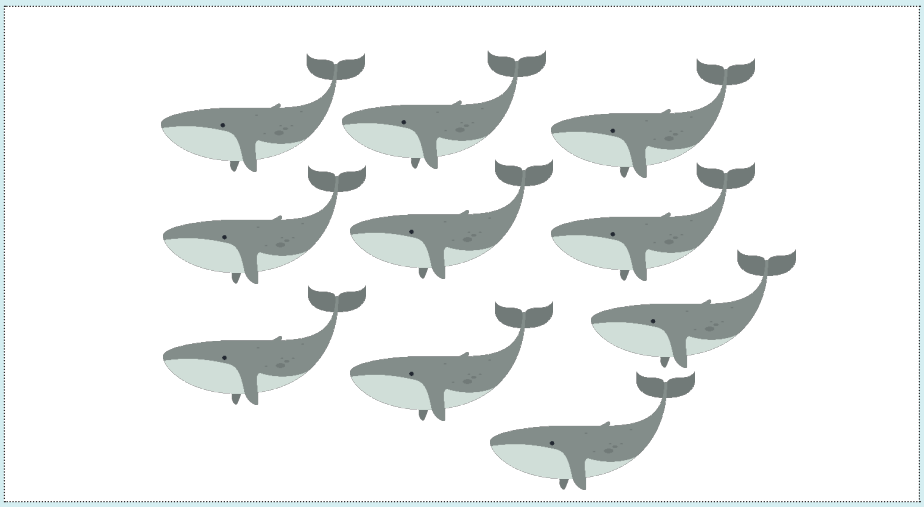

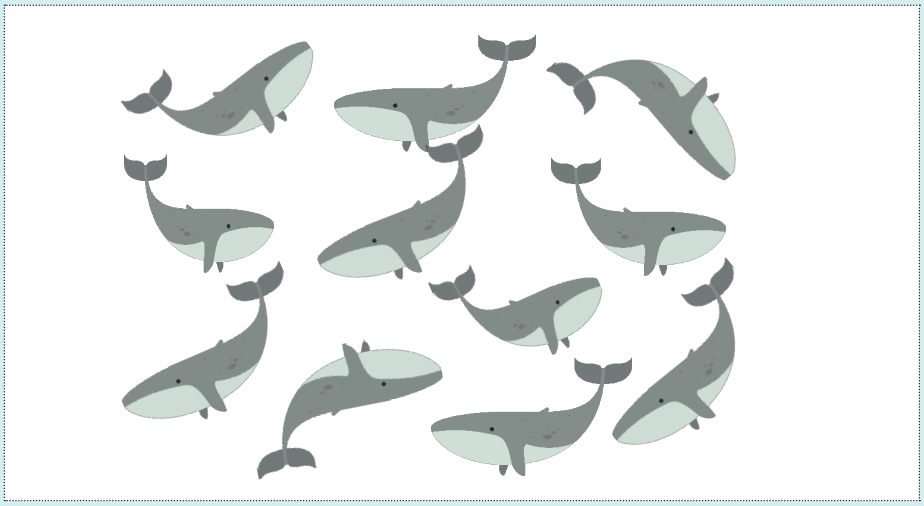

Illustrasjon shutterstock

Forskningsrådet

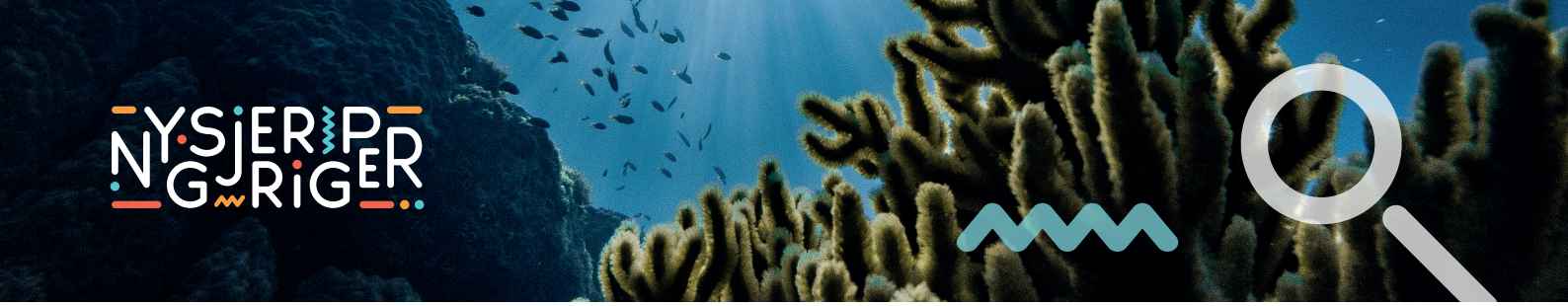

Hvilke tall skjuler seg bak figurene?

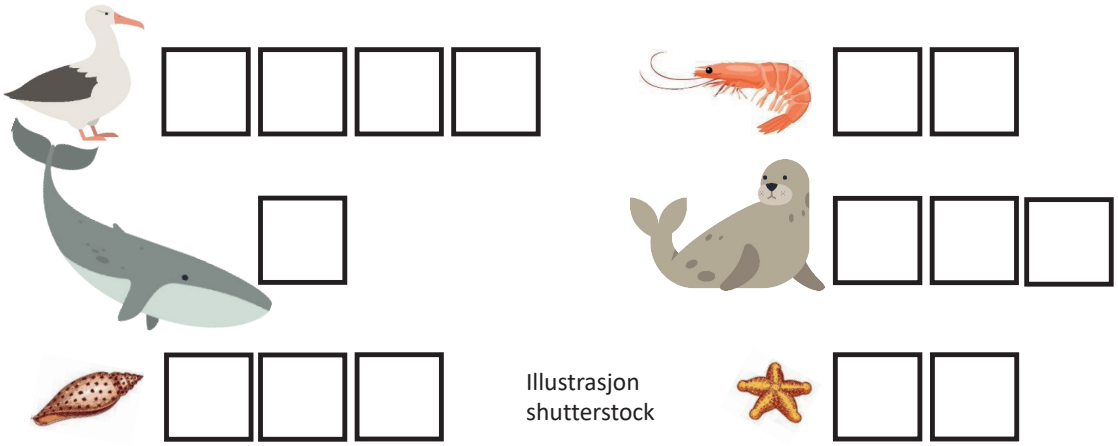

		3	4	5	6	7	8		
11	12	13	14	15		17	18		
21	22	23	24	25	26	27	28	29	30
31		33	34	35	36	37	38		40
41	42	43	44		46	47	48	49	50
51	52	53	54	55		57	58	59	60
	62	63	64			67	68	69	70
71	72	73	74	75	76	77	78	79	80
81		83	84	85	86	87	88	89	90
91	92	93	94	95	96	97	98	99	100

Illustrasjon shutterstock

Gro Wollebæk

Forskningsrådet

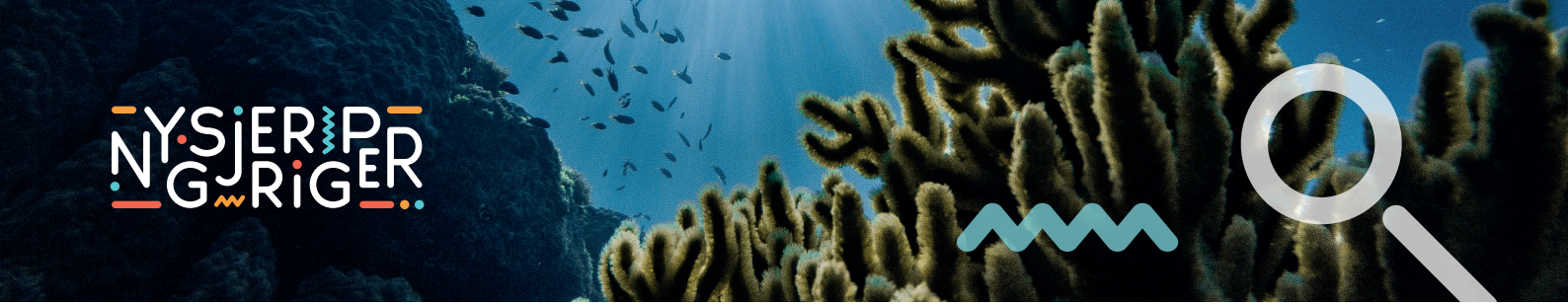

Hvilket tall mangler?

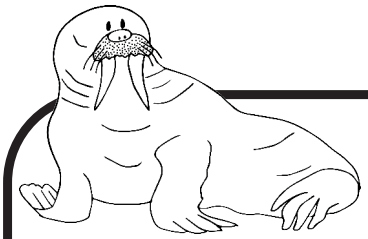

1 + ☐ = 4

2 + ☐ = 6

3 + ☐ = 8

☐ + 2 = 5

☐ + 4 = 7

5 + ☐ = 6

☐ + 3 = 9

5 + ☐ = 10

Gro wollebæk

6 + ☐ = 8

2 + ☐ = 6

5 + ☐ = 5

1 + ☐ = 6

4 + ☐ = 6

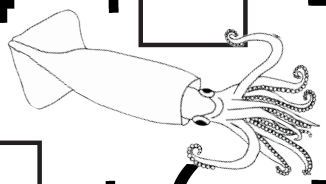

☐ + 6 = 7

☐ + 4 = 8

5 + ☐ = 9

☐ + 3 = 4

6 + ☐ = 10

Gro wollebæk

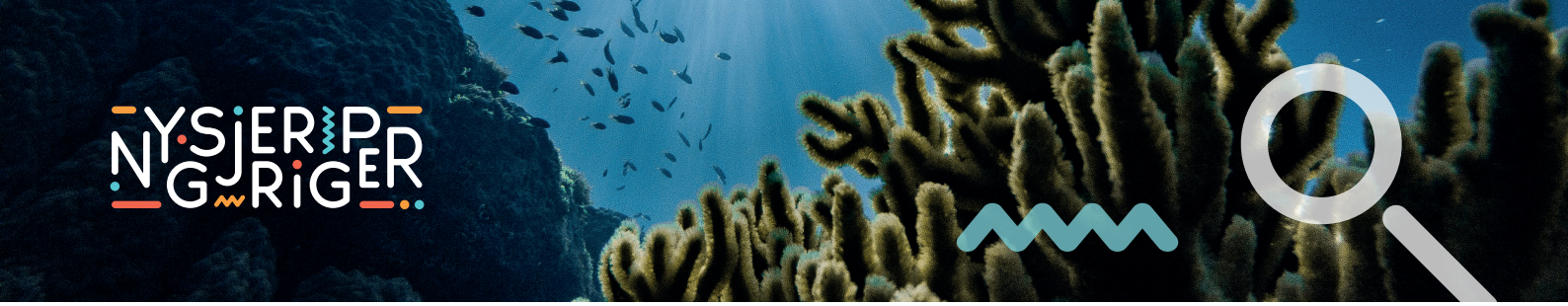

Hvilket tall mangler?

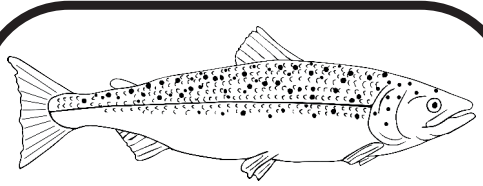

3 + ☐ = 7

4 + ☐ = 8

5 + ☐ = 9

☐ + 3 = 10

☐ + 2 = 7

6 + ☐ = 6

☐ + 2 = 9

5 + ☐ = 8

Gro wollebæk

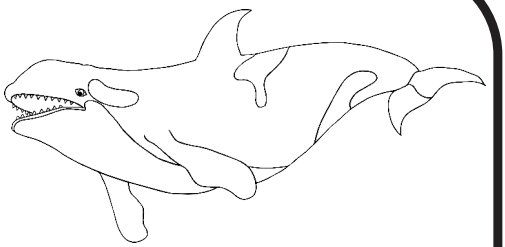

2 + ☐ = 7

5 + ☐ = 8

4 + ☐ = 9

☐ + 6 = 6

☐ + 4 = 7

8 + ☐ = 9

☐ + 3 = 7

4 + ☐ = 10

Gro wollebæk

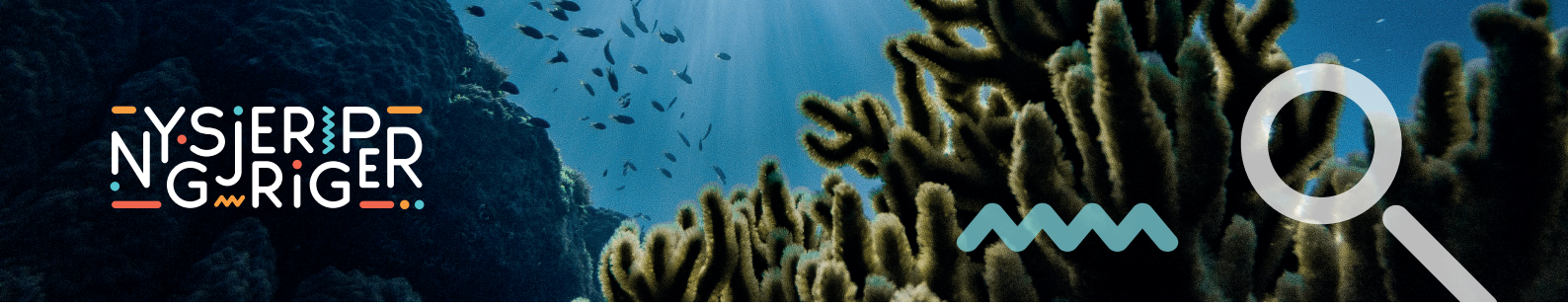

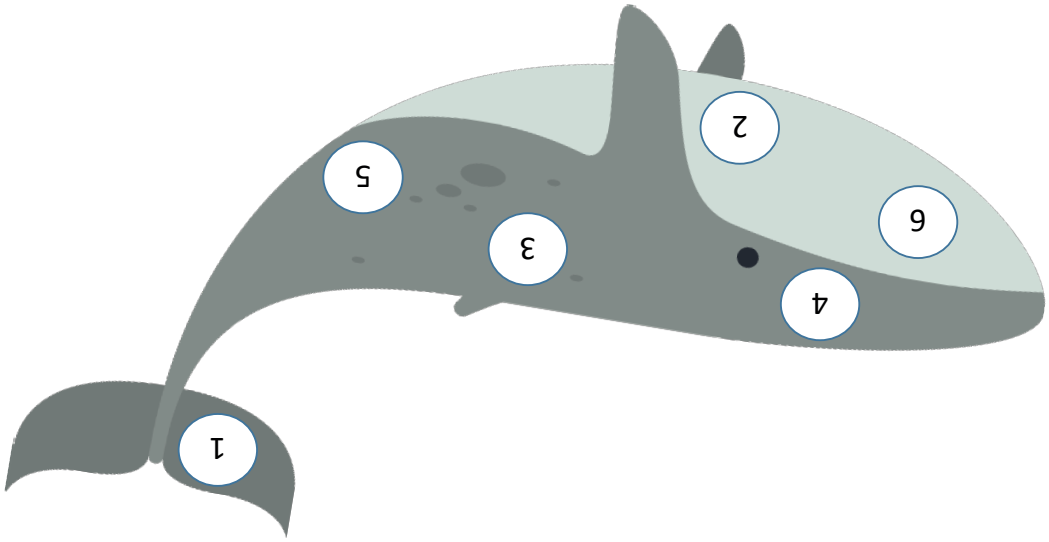

Hvem blir først ferdig?

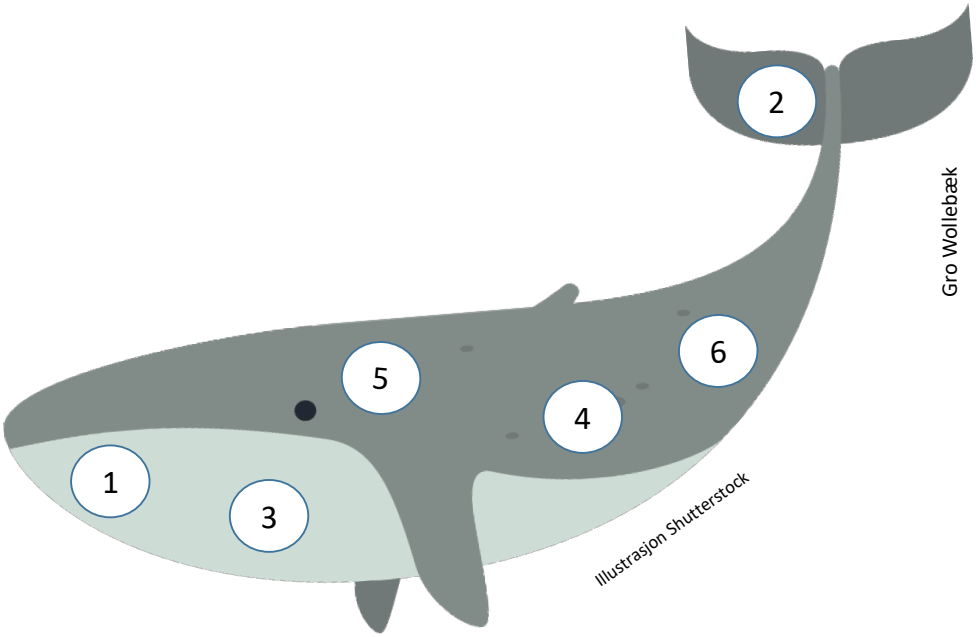

2 elever spiller sammen.
Hver elev ruller en terning annen hver gang. Fargelegg tallet du får.
Hvem får fargelagt alle tallene på sin hval først?

Gro Wollebæk

Illustrasjon Shutterstock

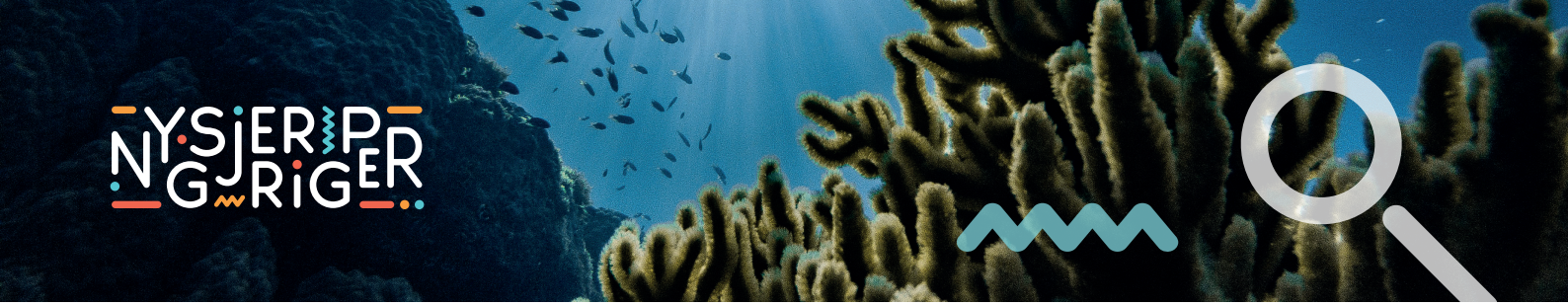

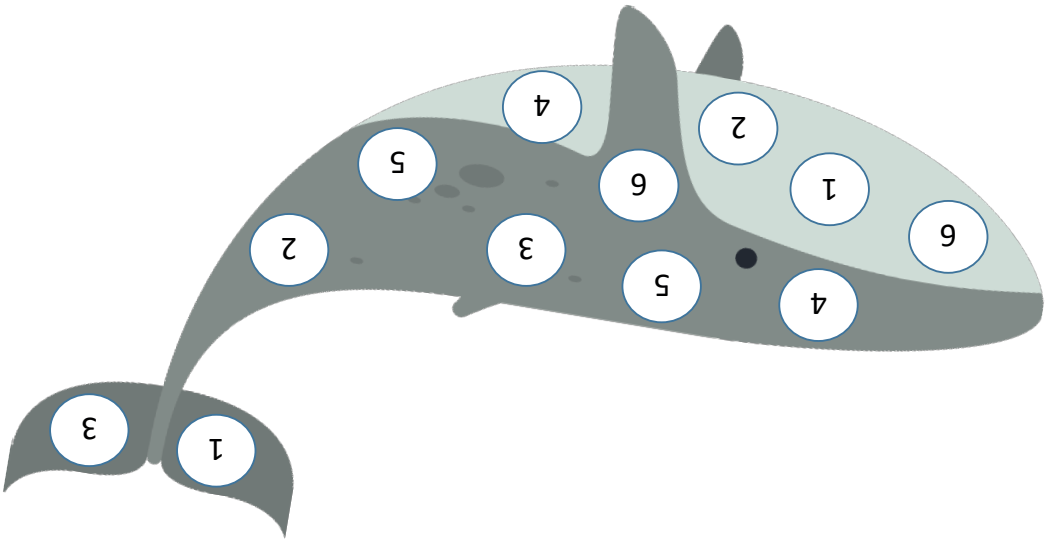

Hvem blir først ferdig?

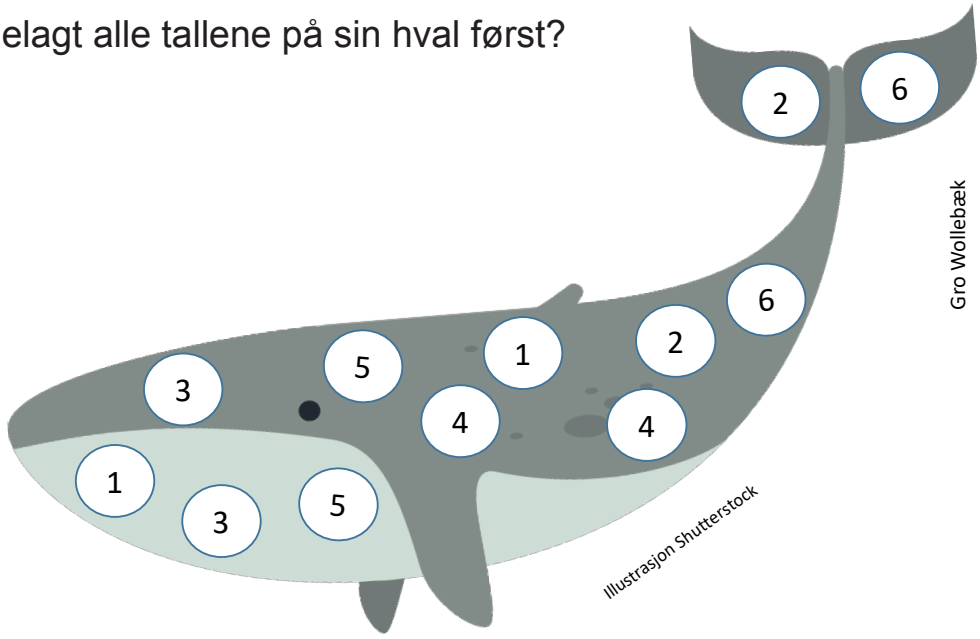

2 elever spiller sammen.
Hver elev ruller en terning annen hver gang.
Fargelegg tallet du får.
Dersom en elev får samme tall som i forrige runde,
gir det rett til et ekstra kast.
Hvem får fargelagt alle tallene på sin hval først?

Gro Wollebæk

Illustrasjon Shutterstock

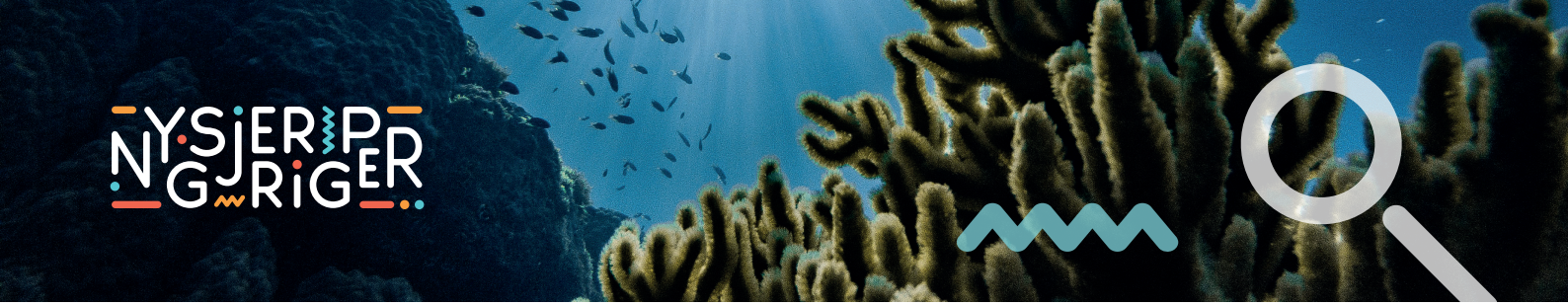

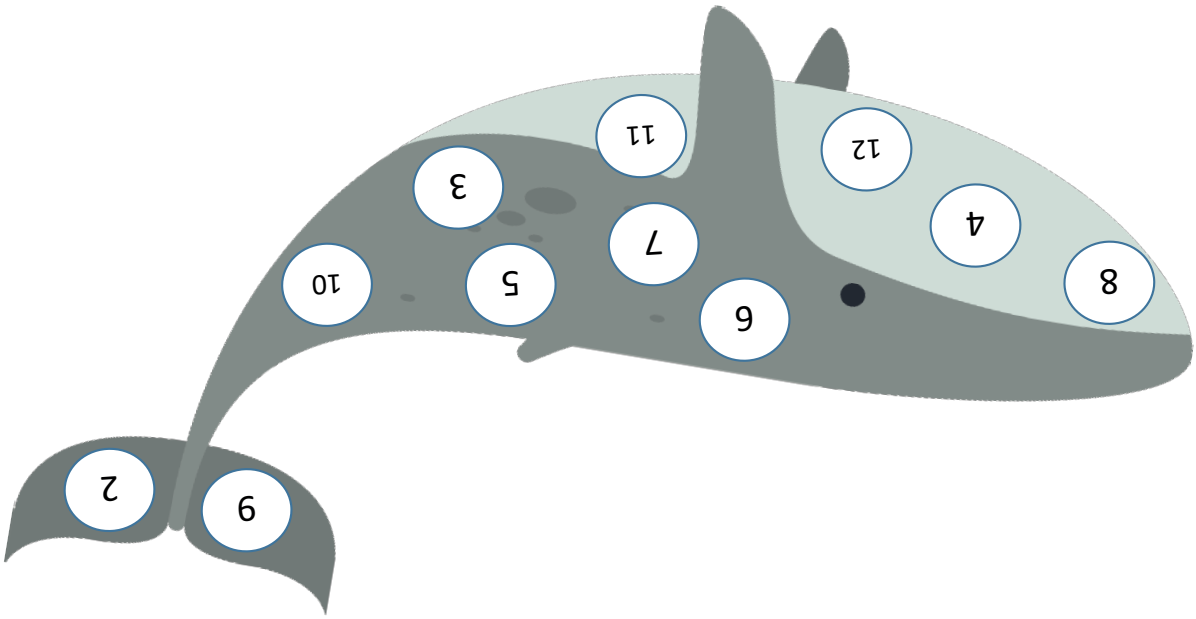

Hvem blir først ferdig?

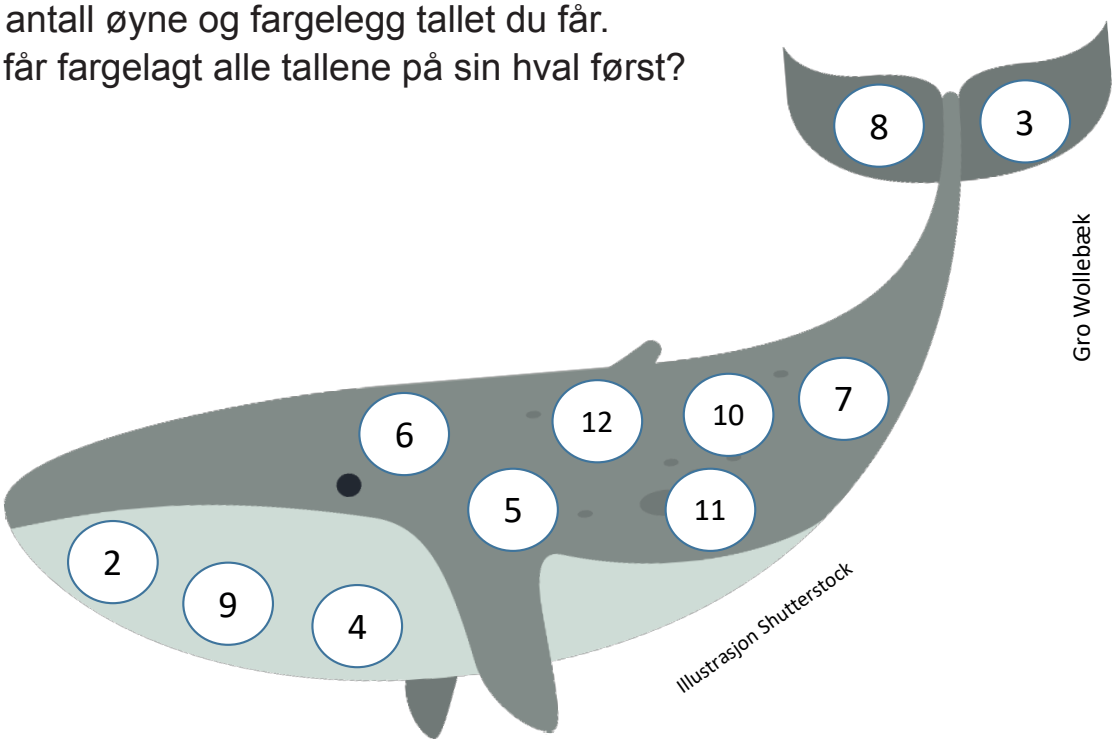

2 elever spiller sammen.
Hver spiller kaster 2 terninger samtidig, annen hver gang.
Adder antall øyne og fargelegg tallet du får.
Hvem får fargelagt alle tallene på sin hval først?

Gro Wollebæk

Illustrasjon Shutterstock

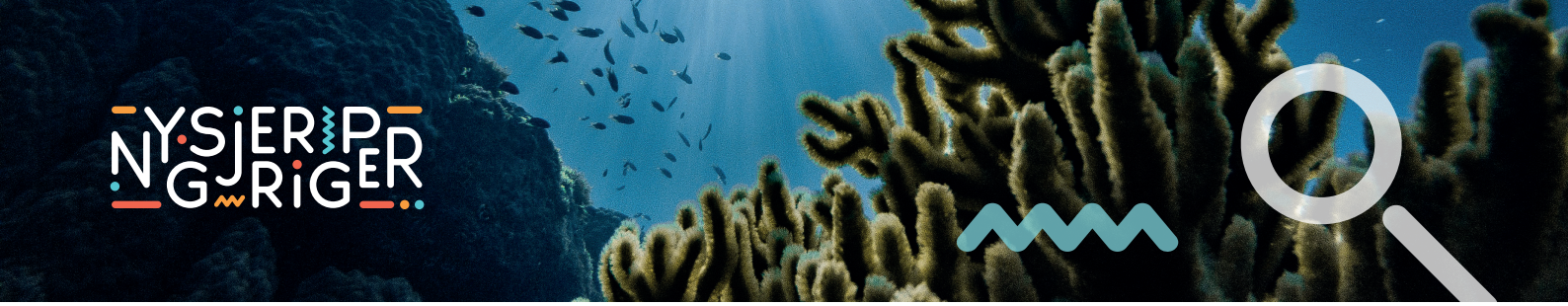

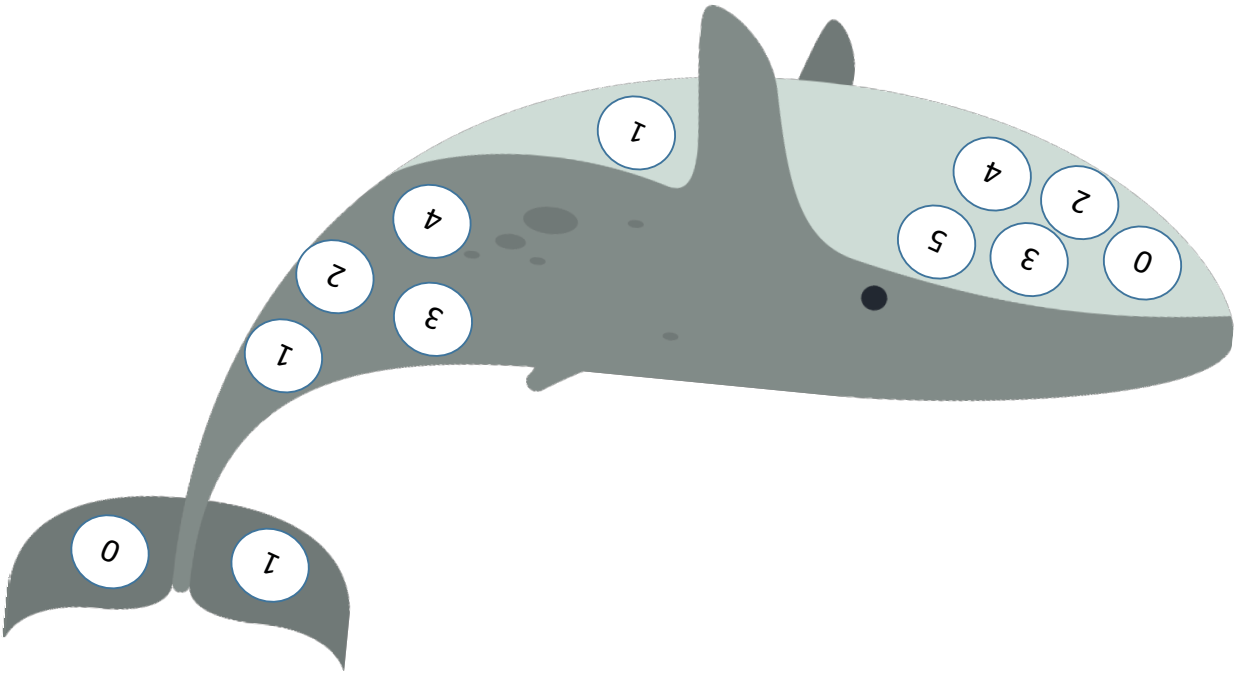

Hvem blir først ferdig?

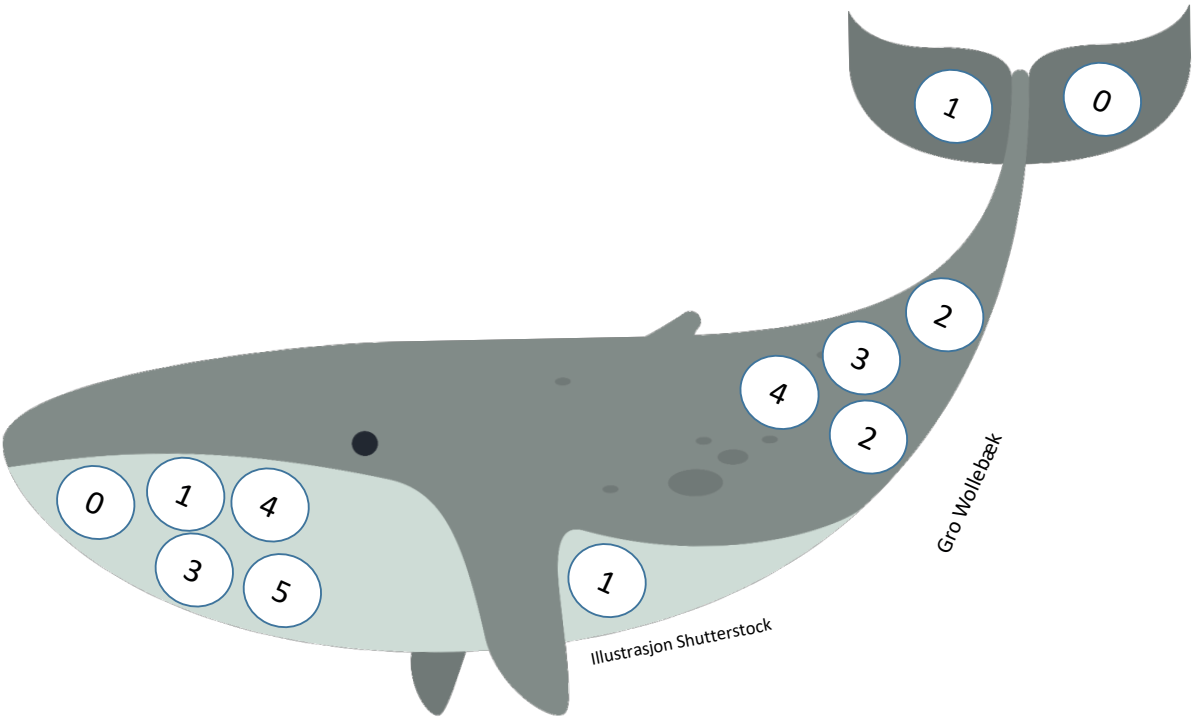

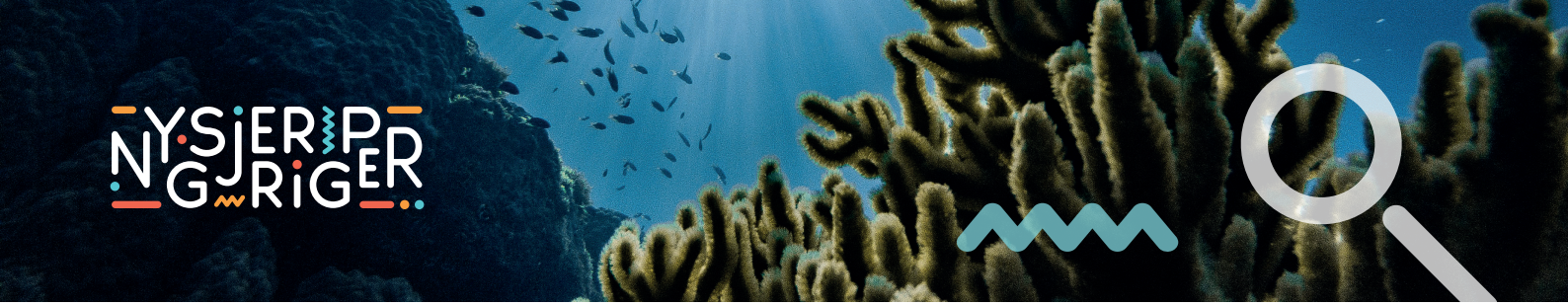

2 elever spiller sammen.
Spiller nr. 1 kaster to terninger samtidig,
Subtraher høyest antall øyne med minst antall øyne og fargelegg tallet du får.
Spiller nr. 2 gjør så det samme.Hvem får fargelagt alle tallene på sin hval først?

Hva er tallet?

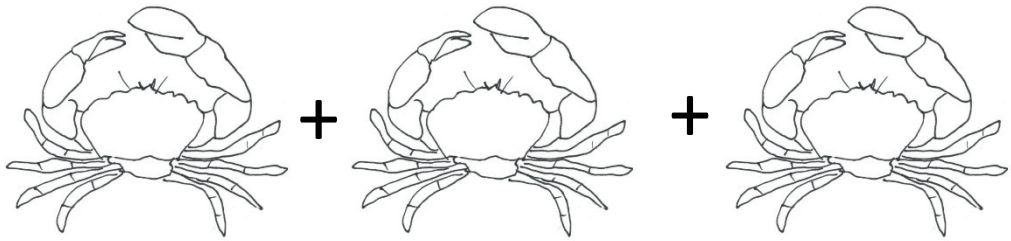

= 42

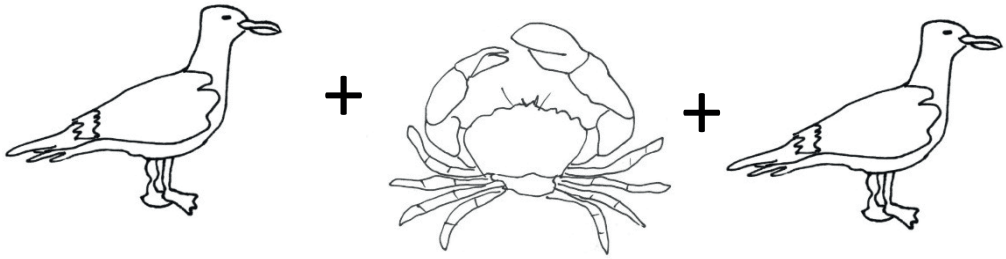

= 28

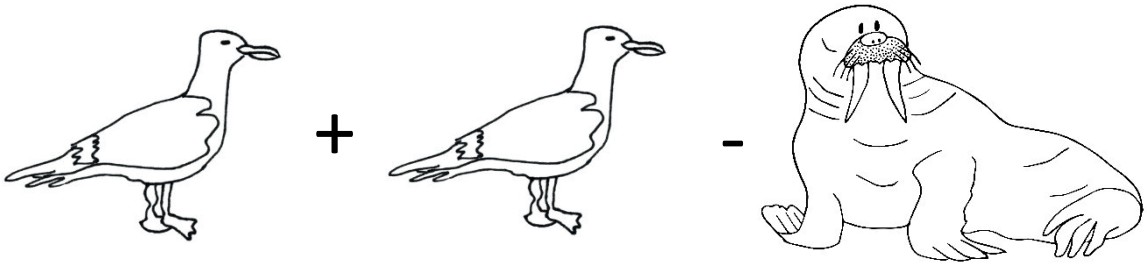

= 8

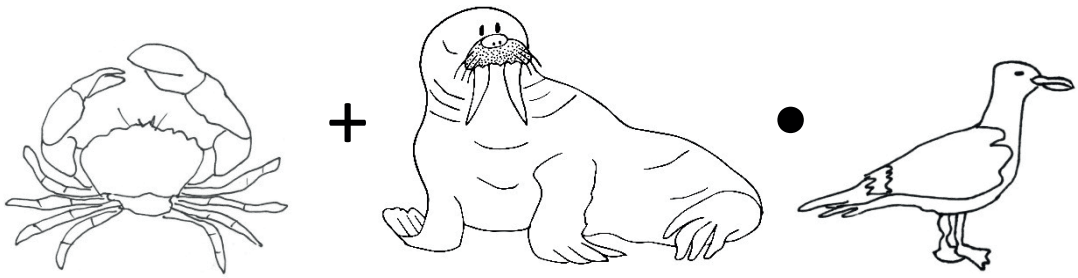

= ?

Hva er tallet?

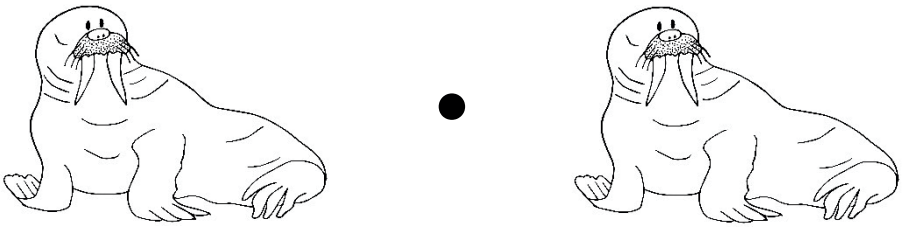

= 64

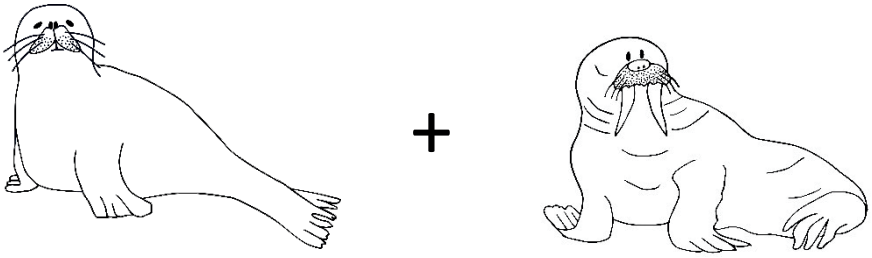

= 29

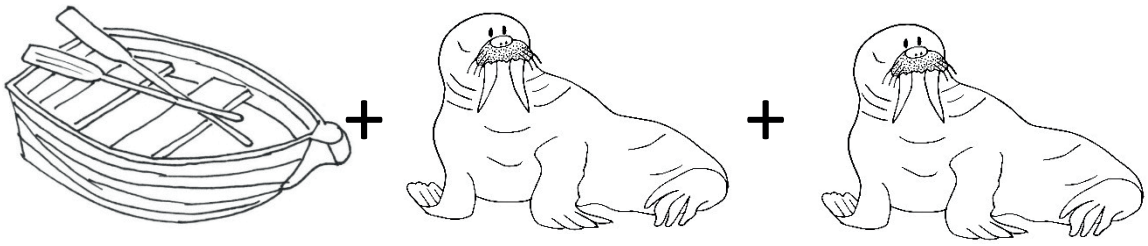

= 40

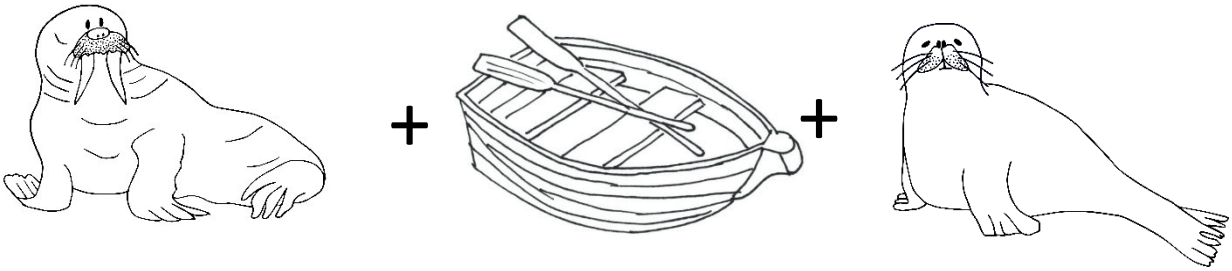

= ?

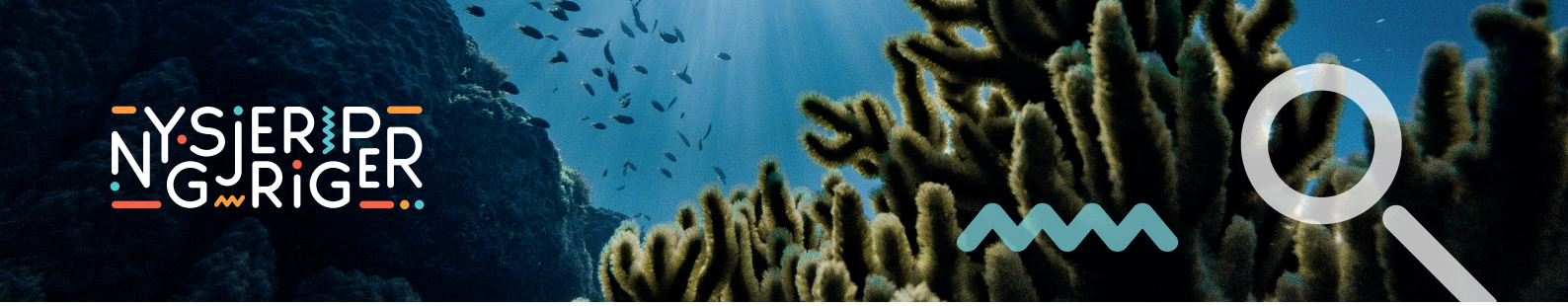

Hva er tallet?

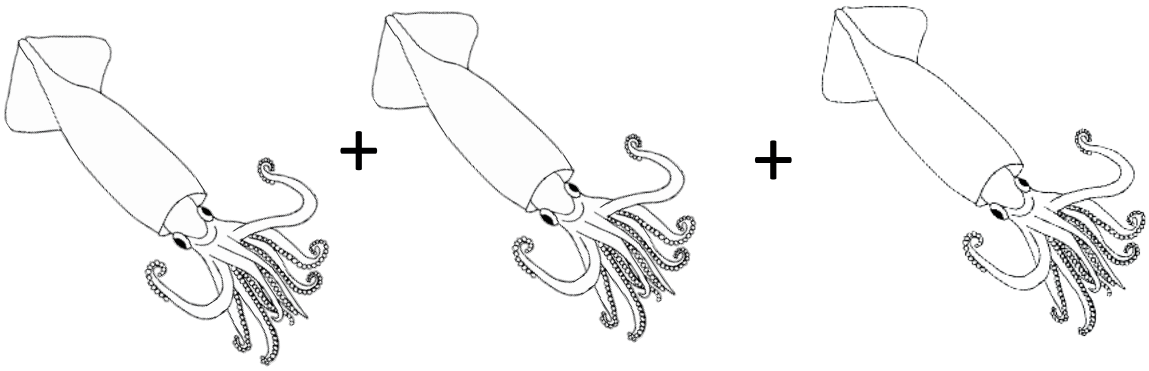

= 27

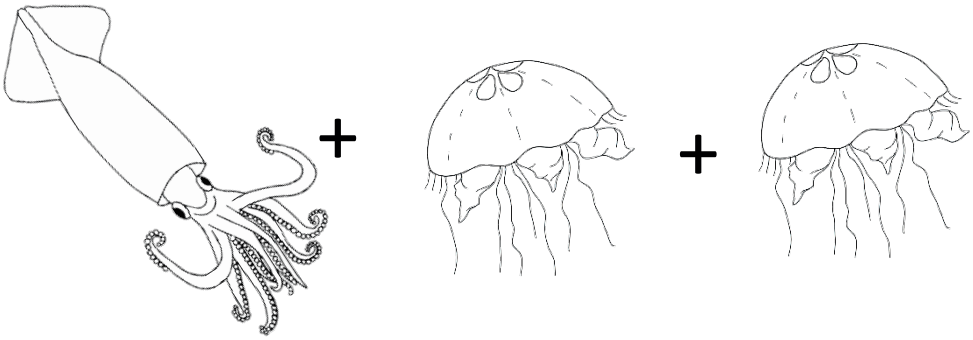

= 19

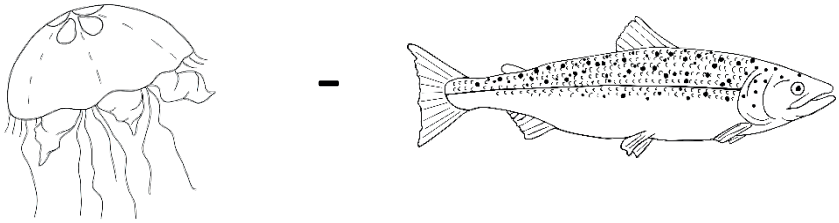

= 1

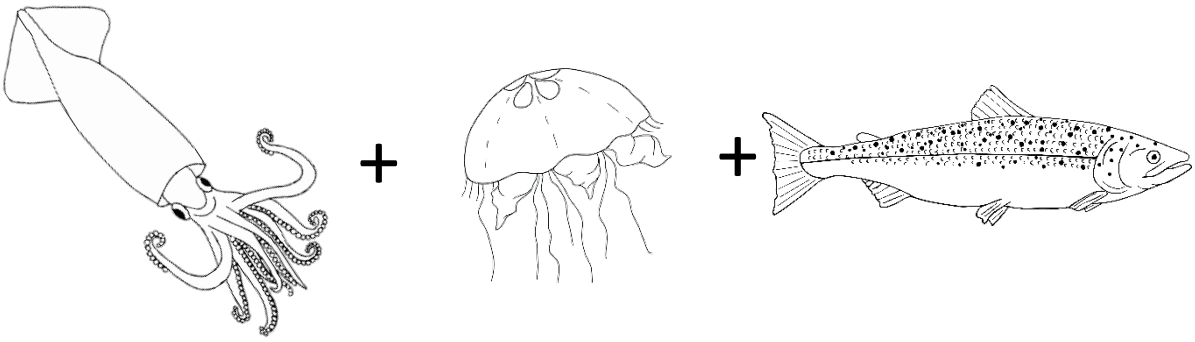

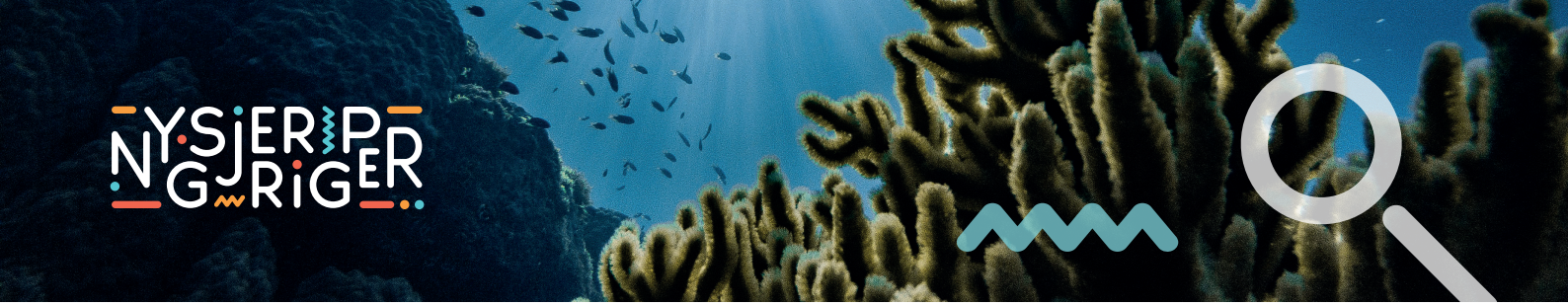

= ?

Hva er tallet?

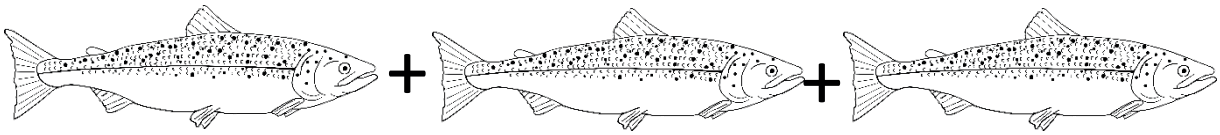

= 60

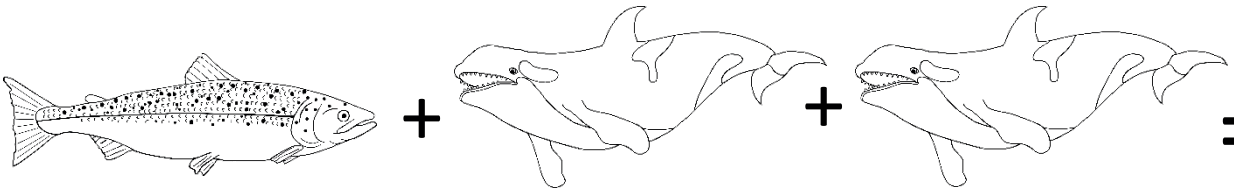

= 26

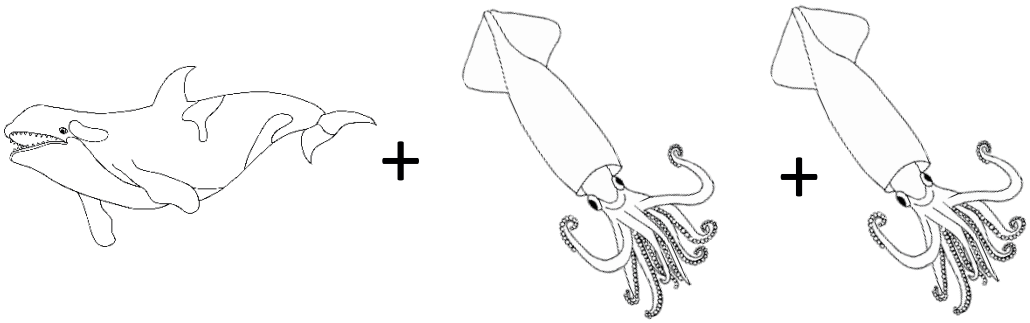

= 7

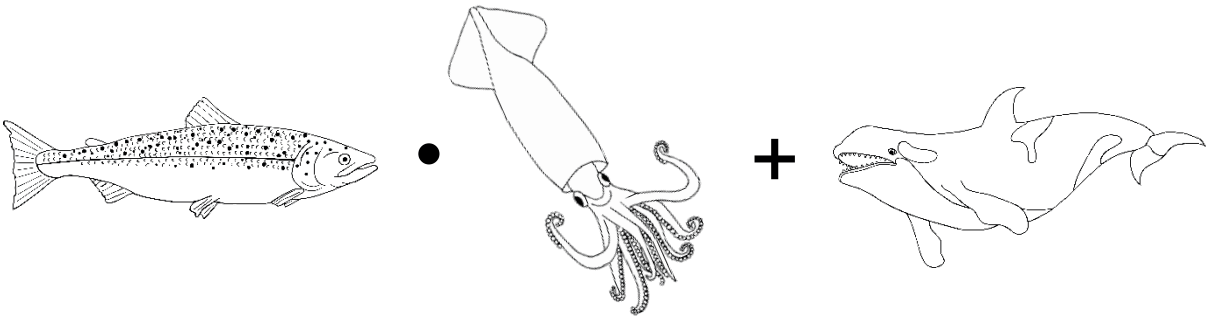

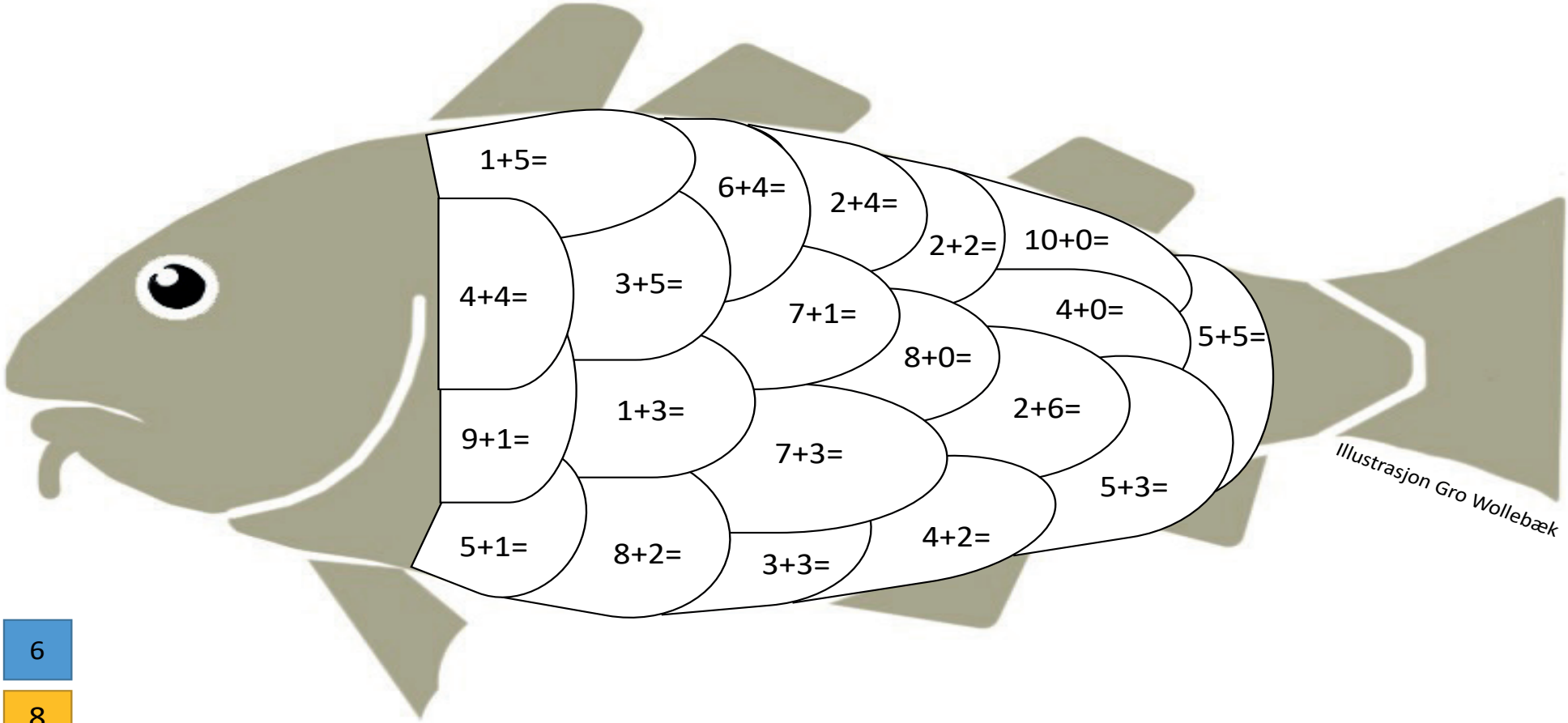

= ?

Illustrasjon Gro Wollebæk

6

8

10

4

Regn ut stykkene og fargelegg rutene med riktig farge

Forskningsrådet

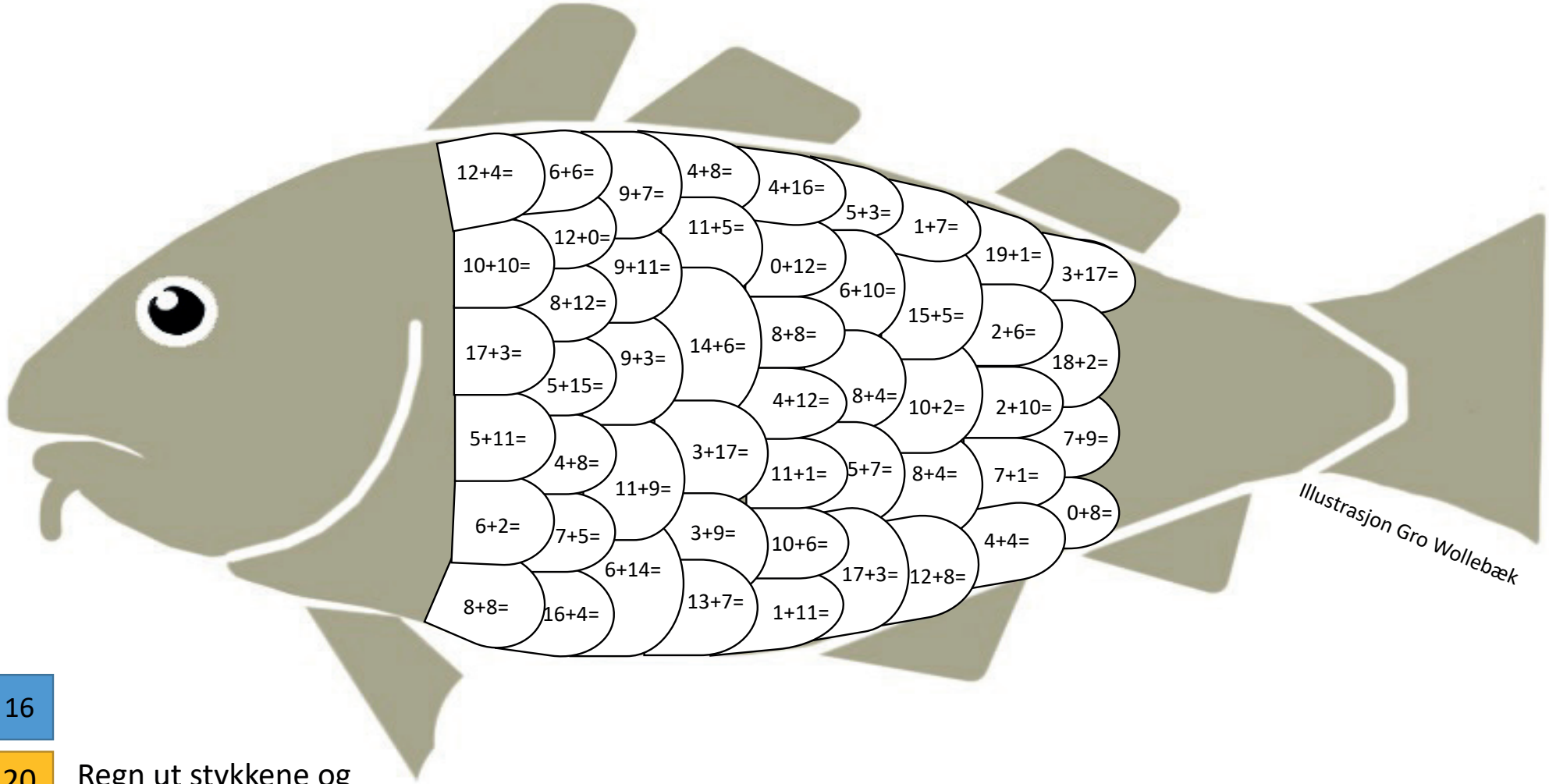

Illustrasjon Gro Wollebæk

16

20

12

8

Regn ut stykkene og fargelegg rutene med riktig farge

Forskningsrådet